


Übung


Zahlzerlegung der 7
am Zehnerstreifen

Zehnerstreifen



3 und ?


Zehnerstreifen



Richtig! 3 und 4


Jetzt weißt du, was du
machen musst.
Dann kann es ja losgehen.

Zehnerstreifen




— und —

Zehnerstreifen




— und —

Zehnerstreifen




— und —

Zehnerstreifen




— und —

Zehnerstreifen




Prima! 7 und 0

Zehnerstreifen




— und —

Zehnerstreifen




— und —

Zehnerstreifen



— und —

Zehnerstreifen




Genau! 0 und 7

Zehnerstreifen




— und —

Zehnerstreifen




— und —

Zehnerstreifen




— und —

Zehnerstreifen




— und —

Zehnerstreifen




— und —

Zehnerstreifen




— und —

Zehnerstreifen




_____ und _____

Zehnerstreifen



_____ und _____

Zehnerstreifen



— und —

Geschafft!
Du kannst gerne
nochmal alles
anschauen und üben.