Übung

Zahlauffassung am 100er-Rechenrahmen
(schnelles Sehen)

Welche Zahl ist eingestellt?

Sprich die Zahl laut und schreibe sie auf ein kariertes Blatt Papier oder in dein Matheheft.

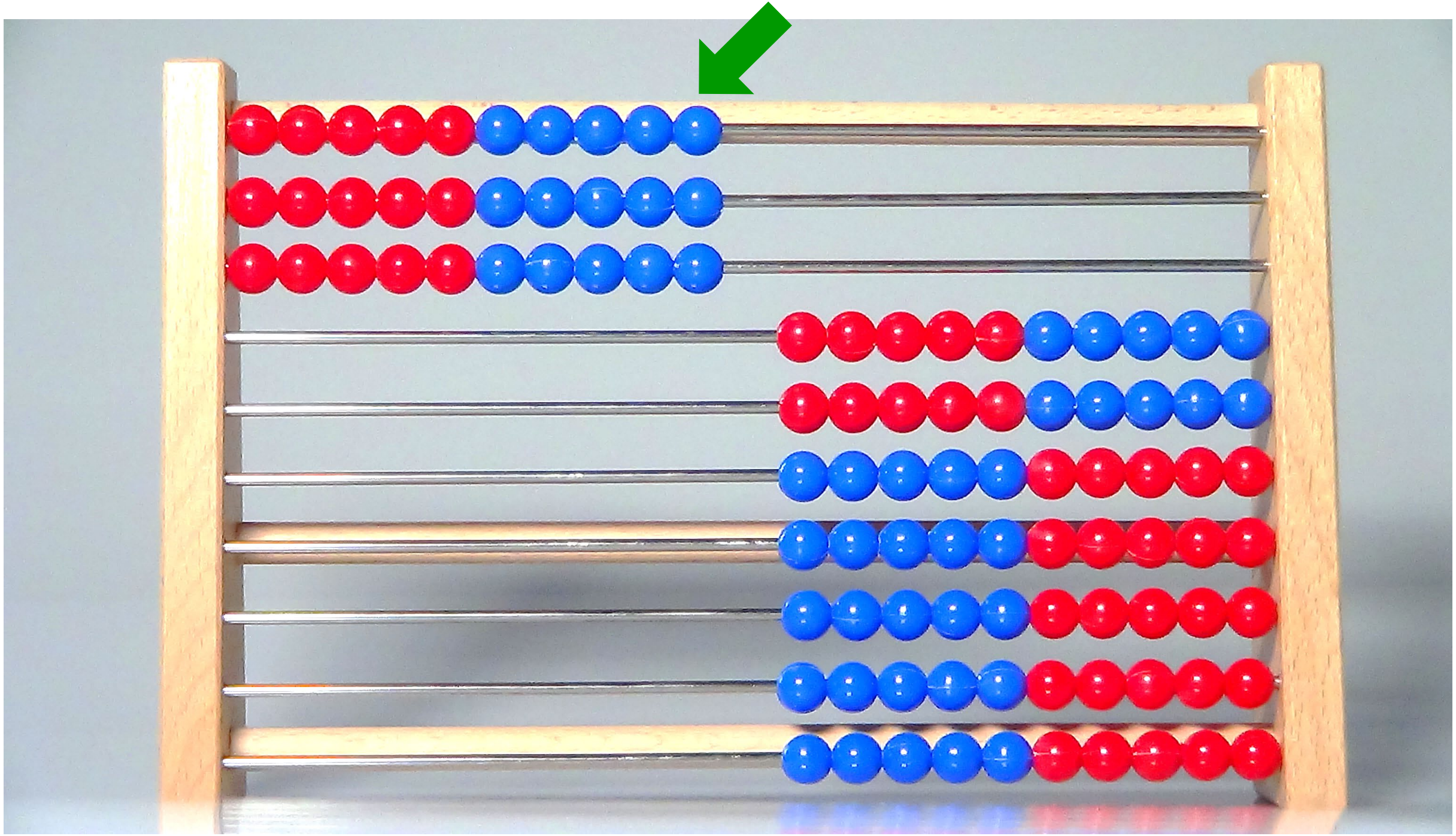

	30		

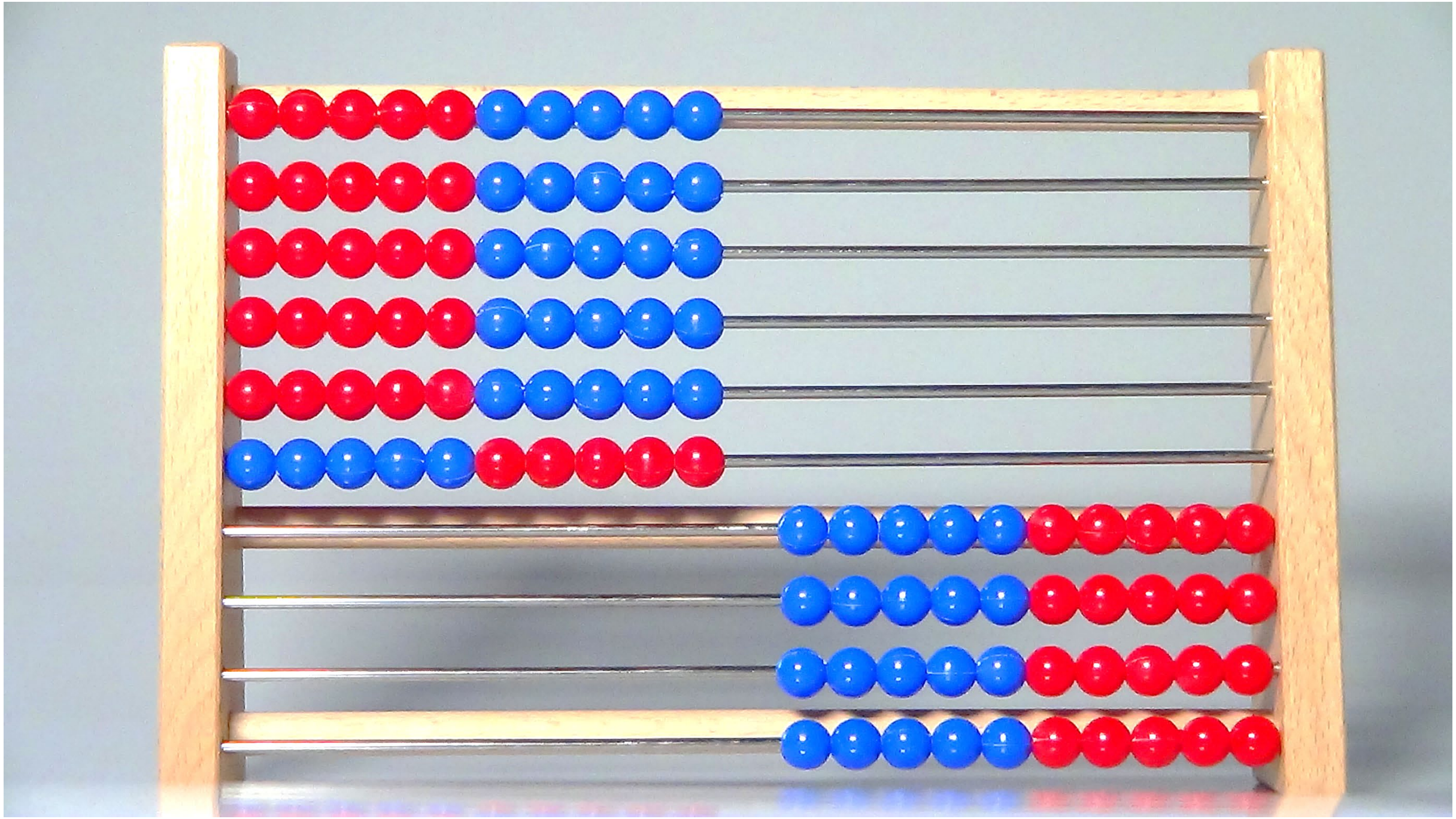

	60		

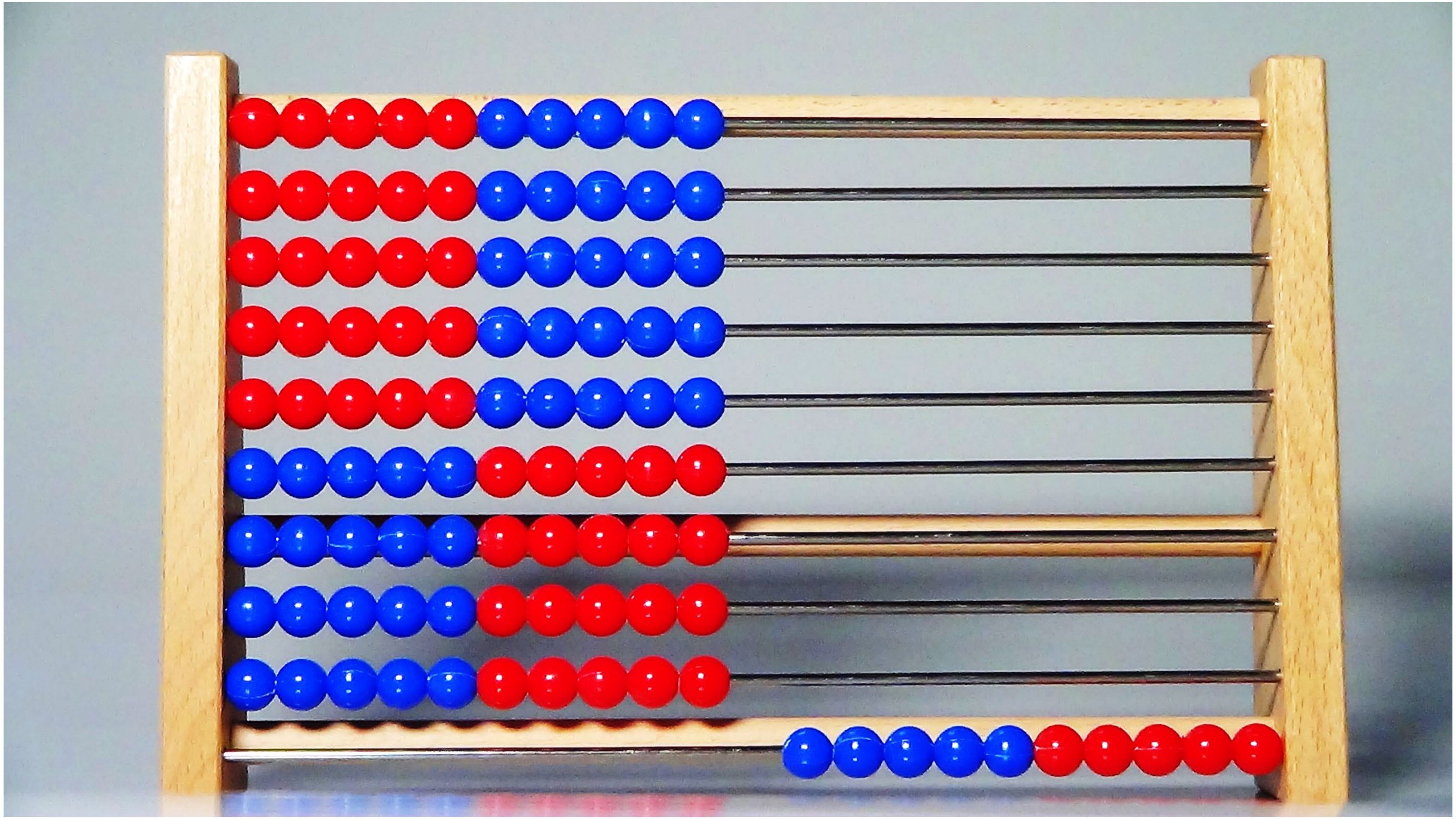

	90		

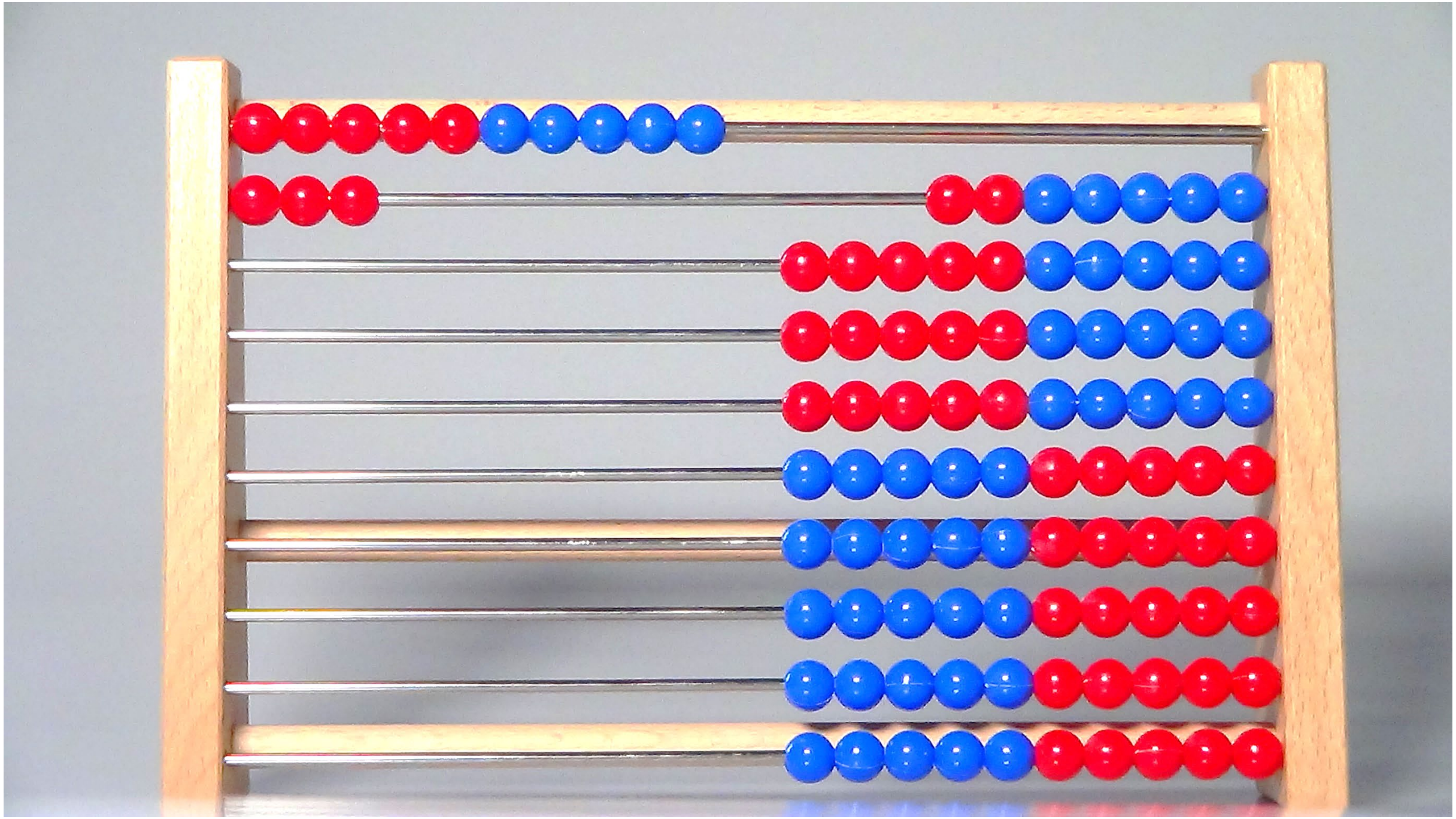

	1	3	

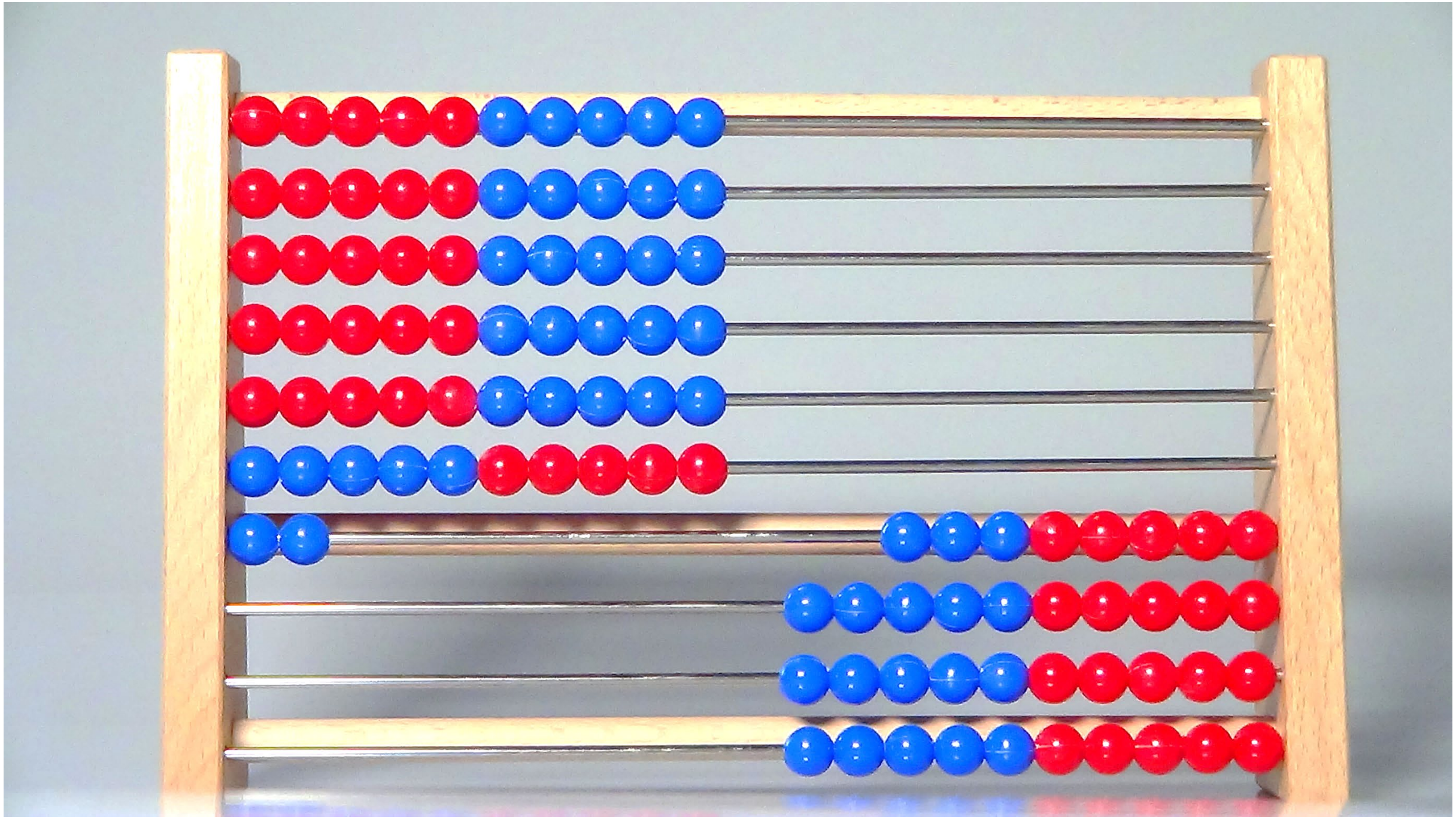

	6	2	

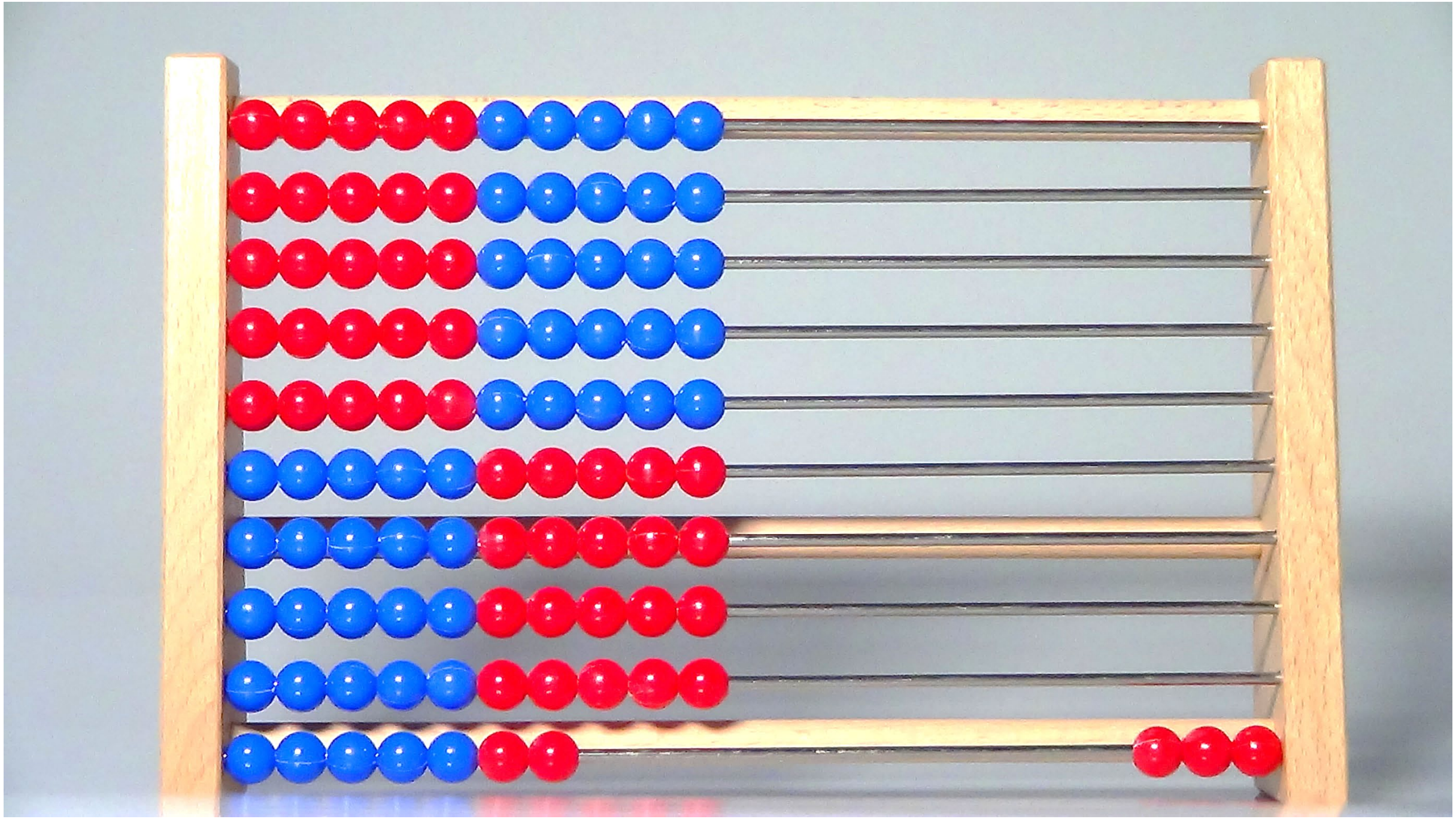

	97		

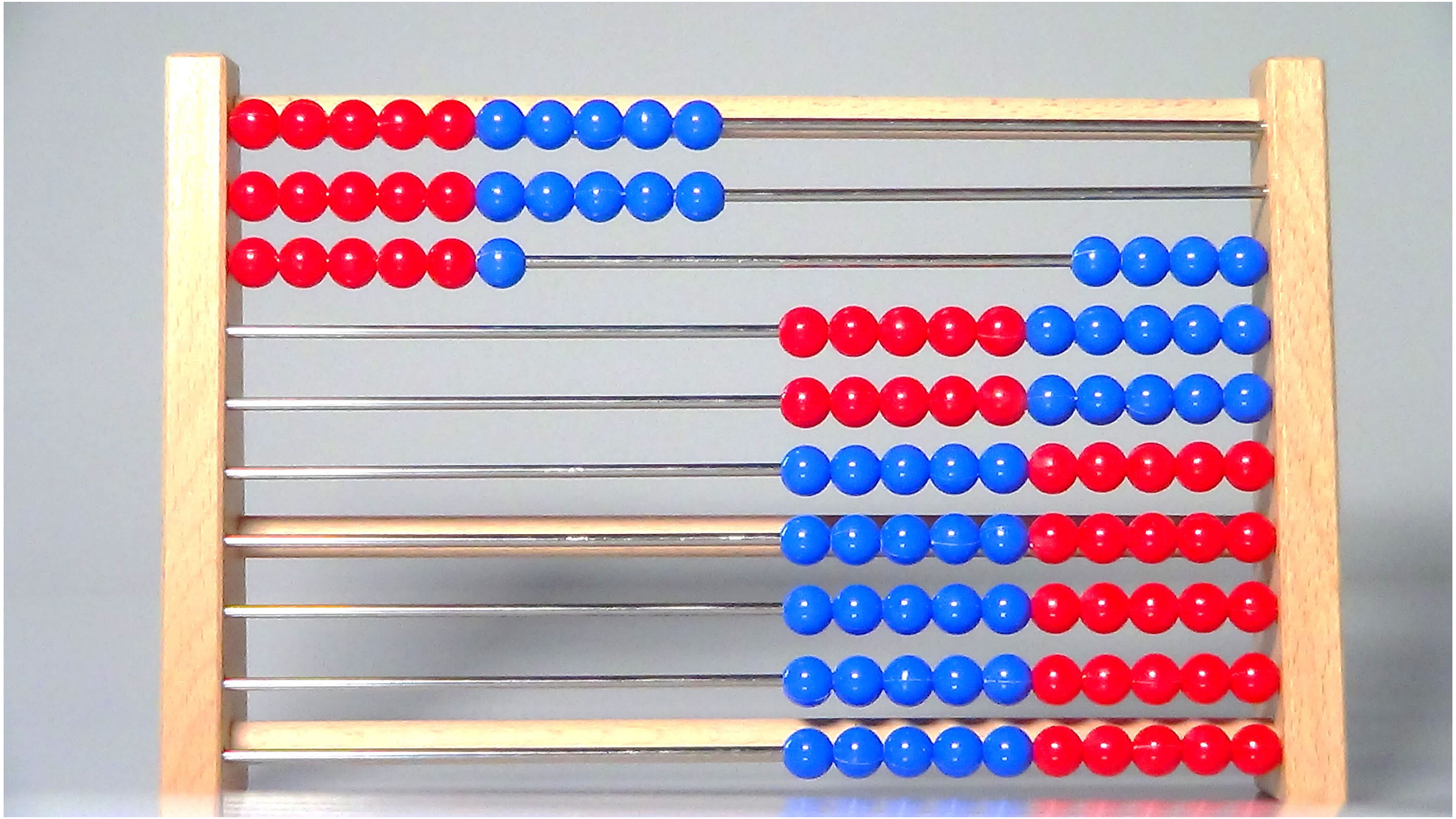

26

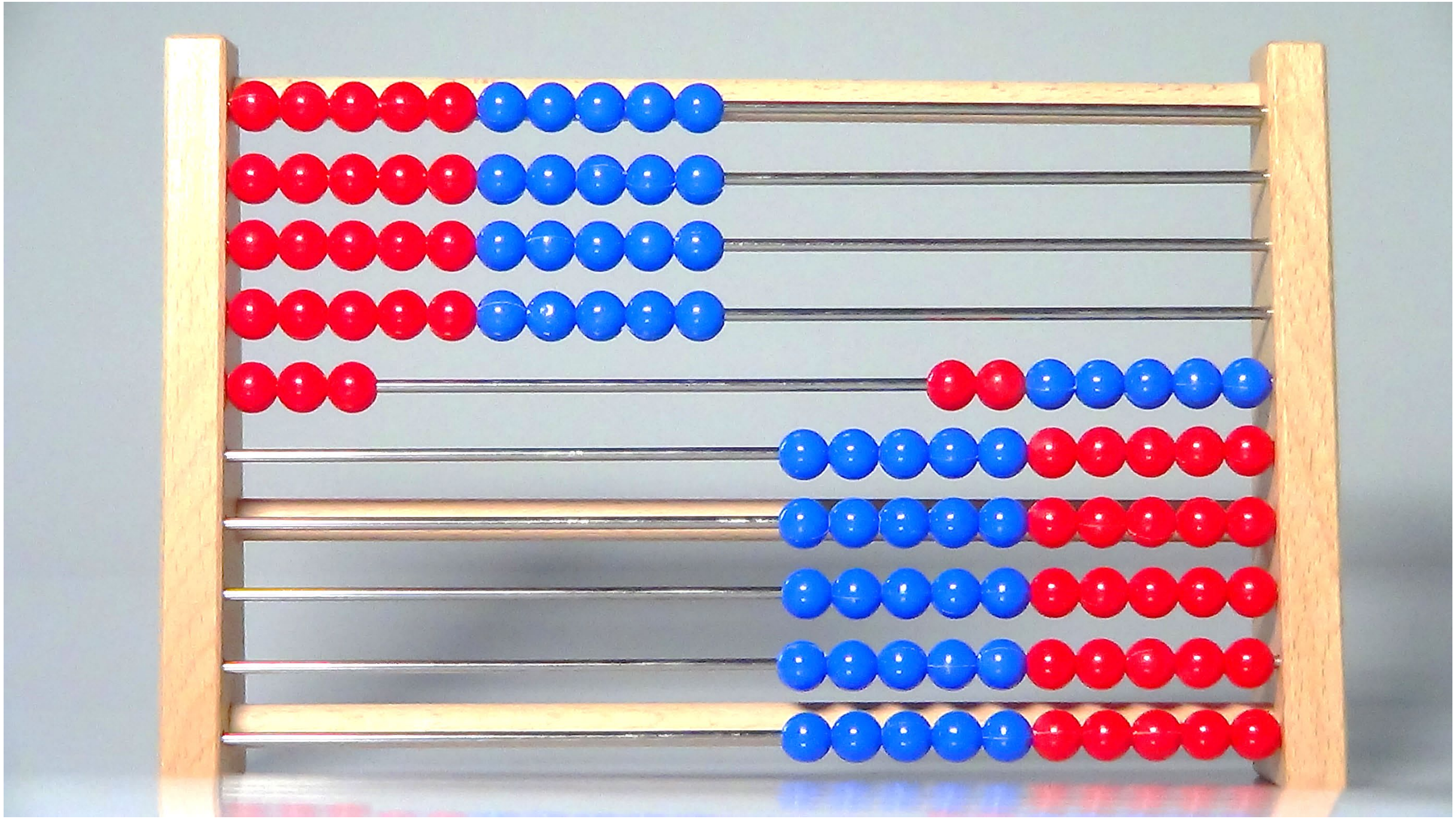

	4	3	

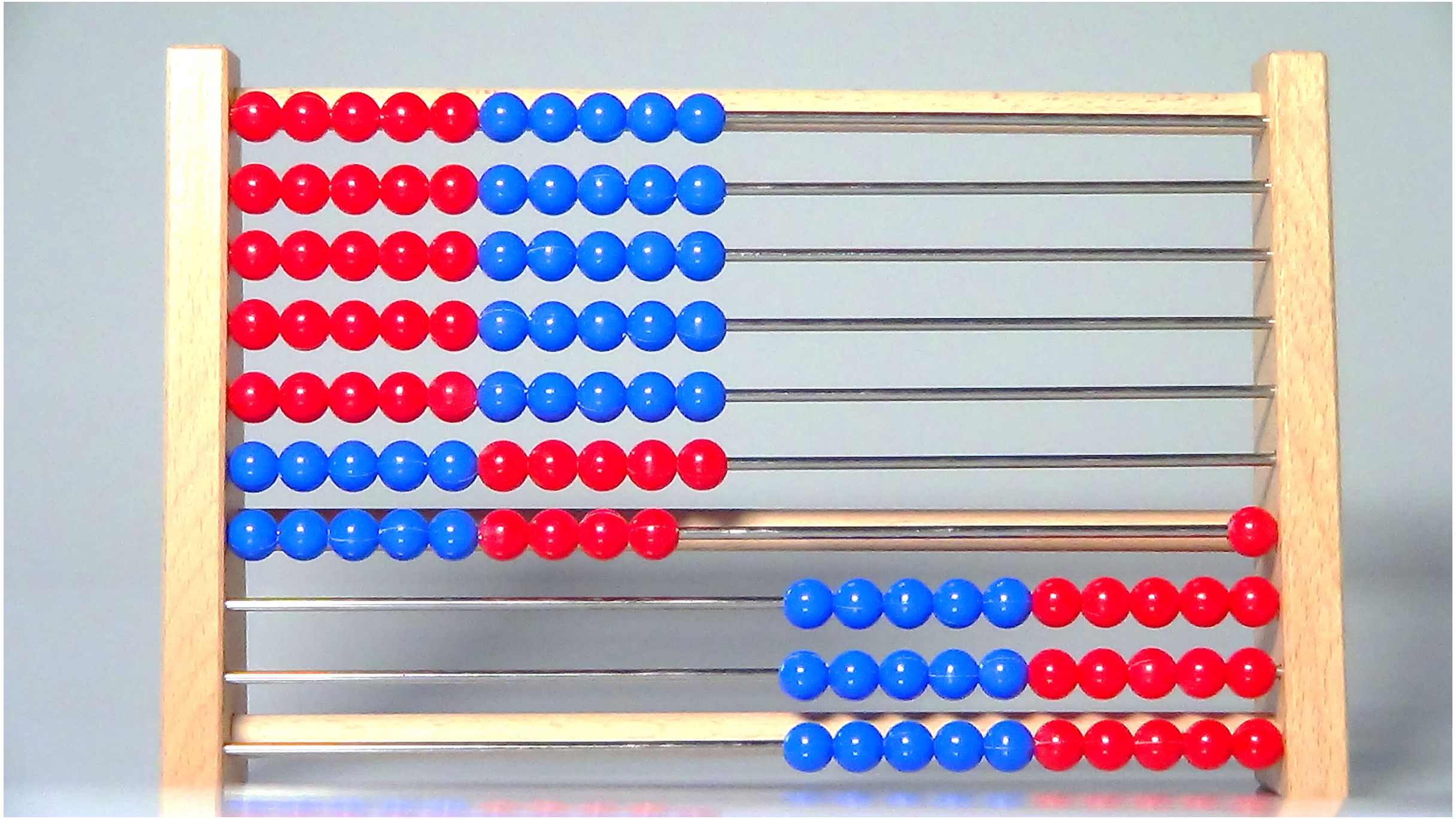

	6	9	

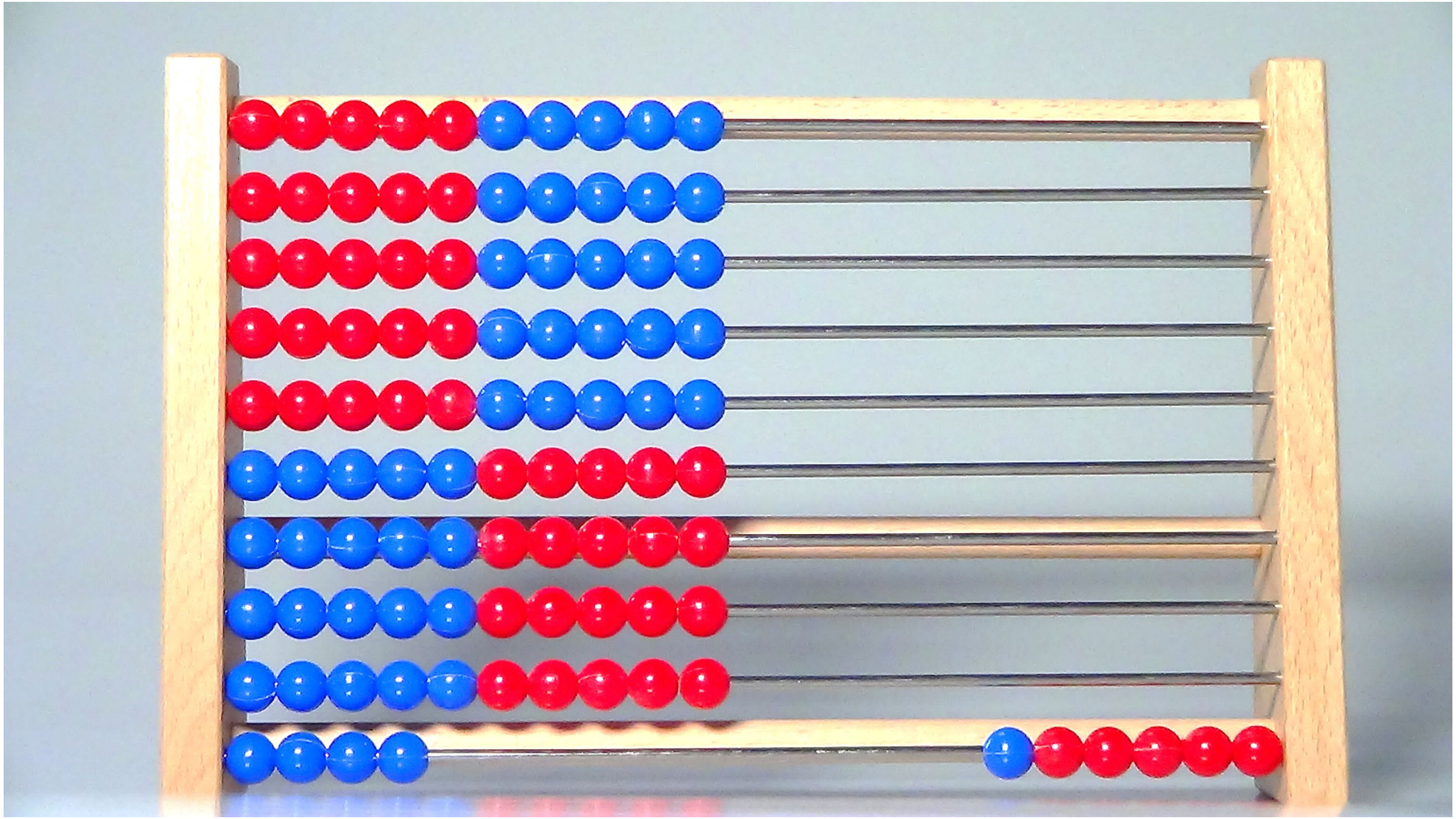

	9	4	

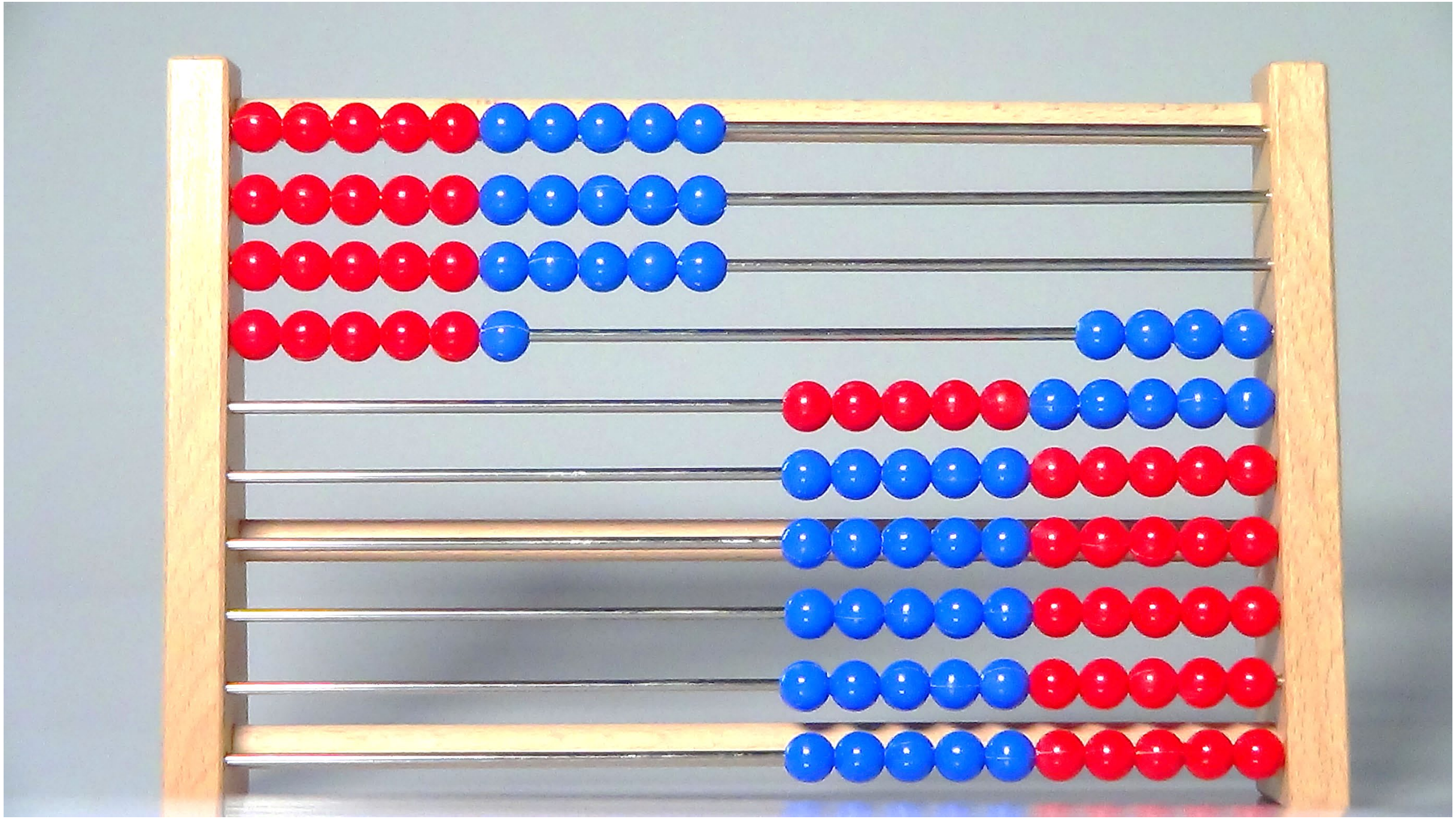

	3	6	

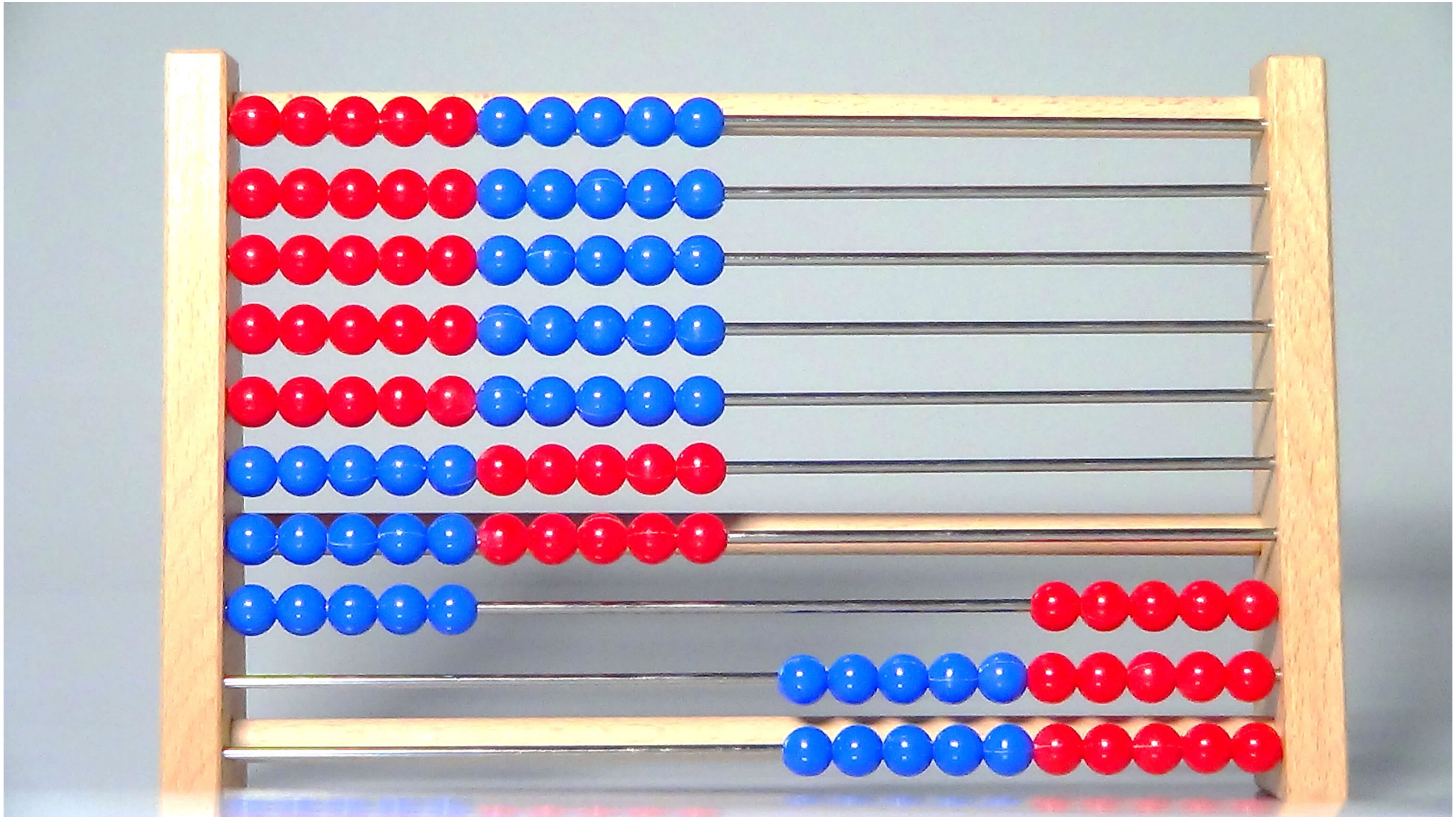

	7	5	

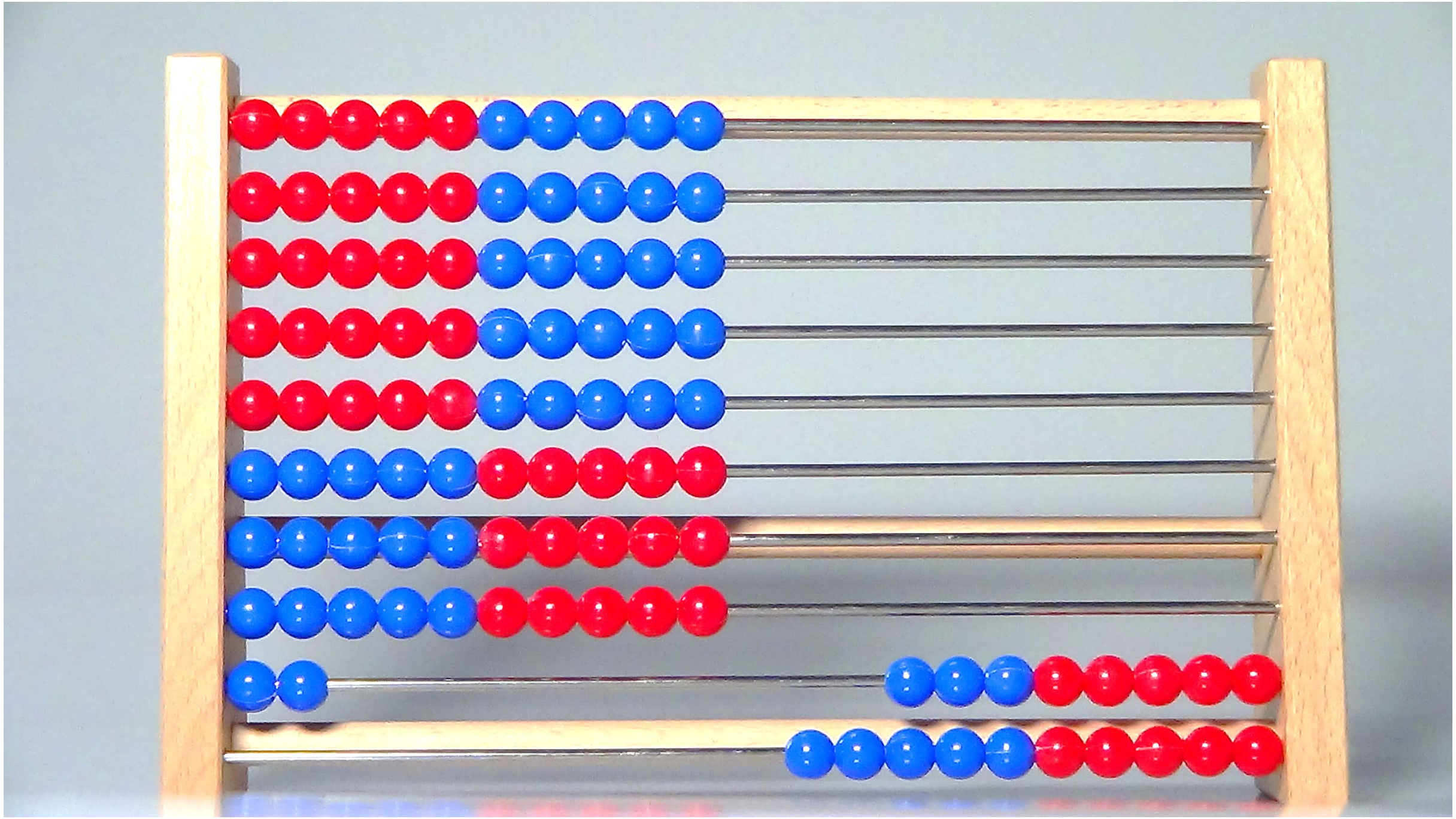

	8	2	

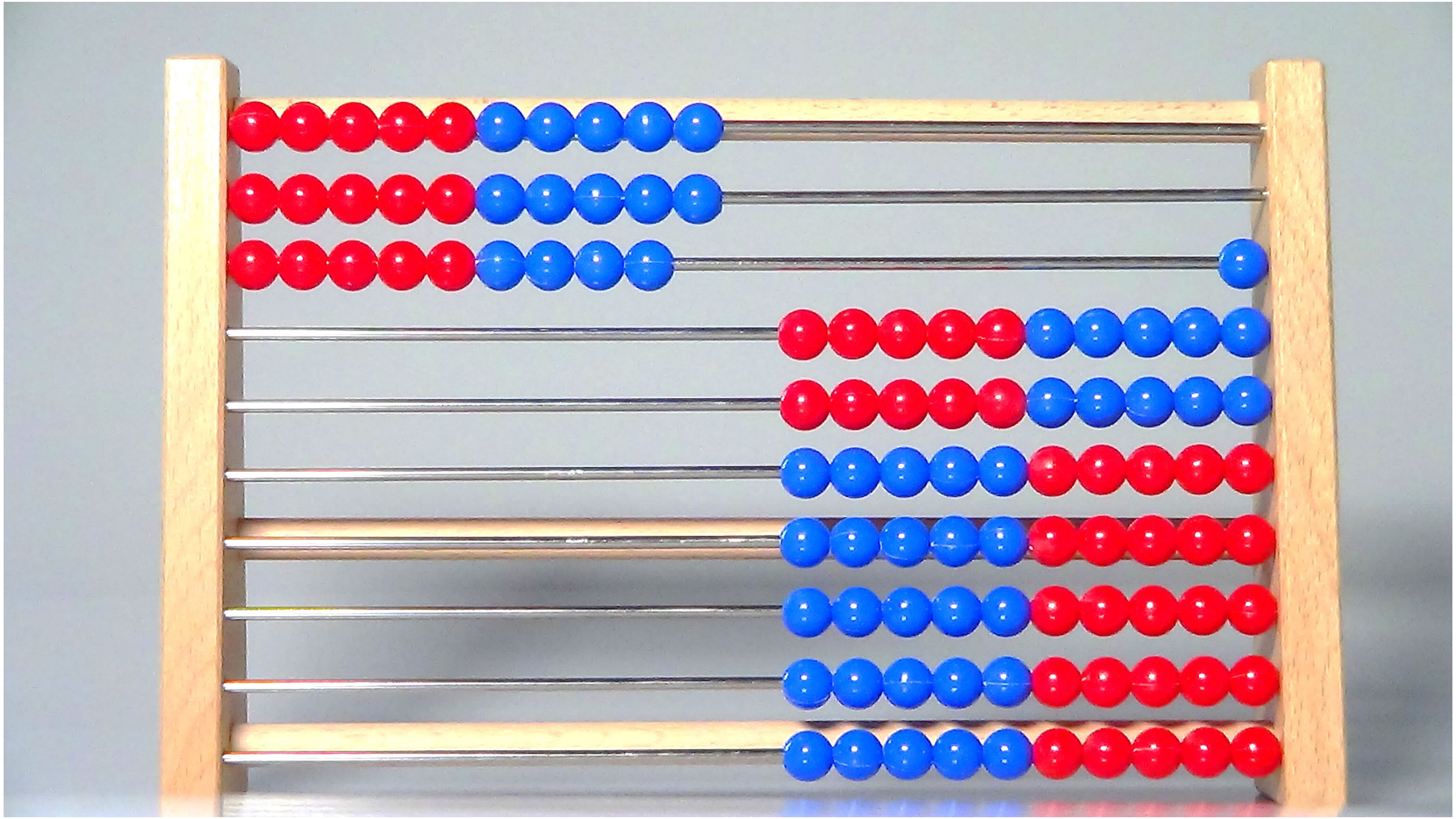

29

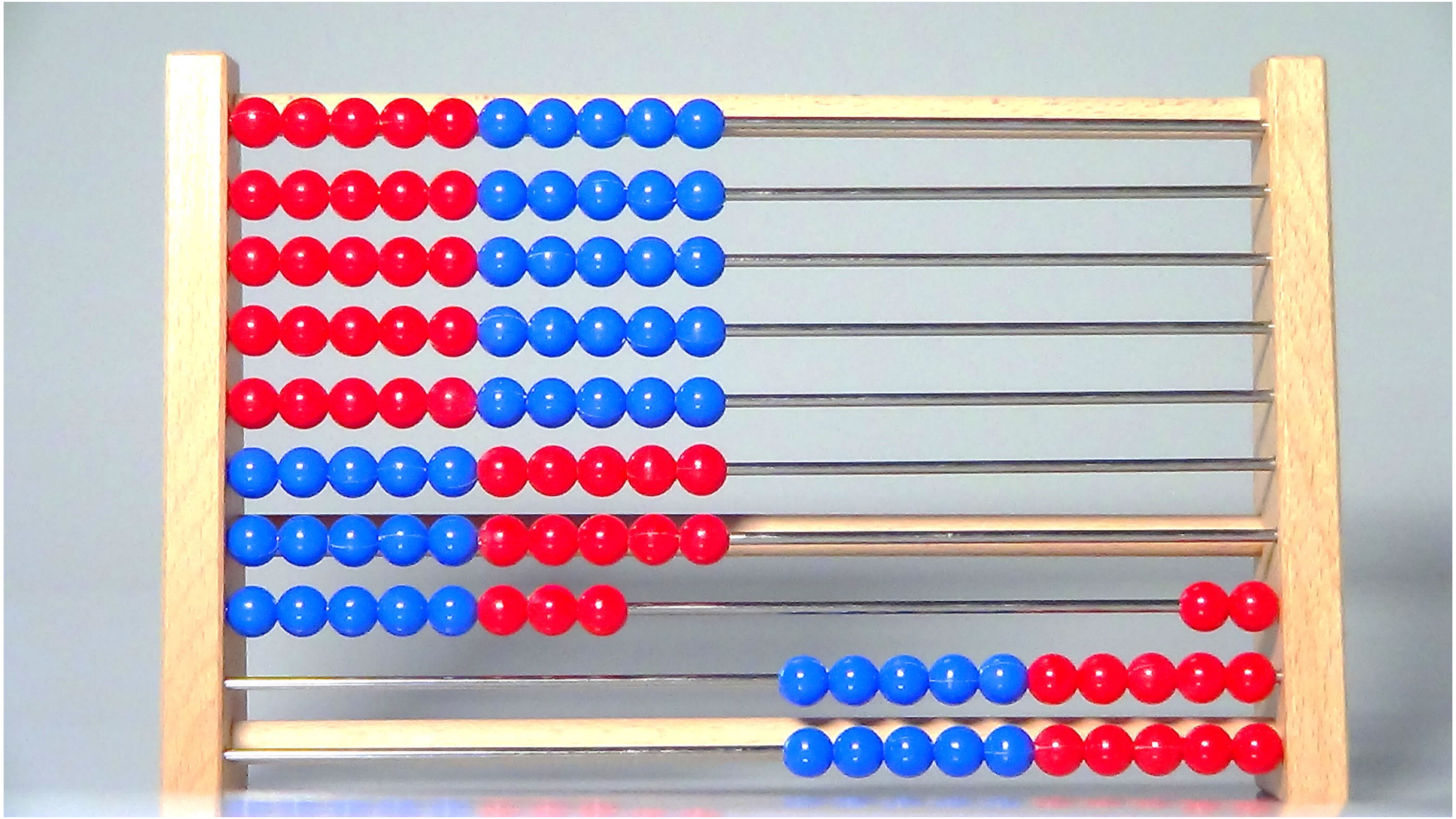

	7	8	

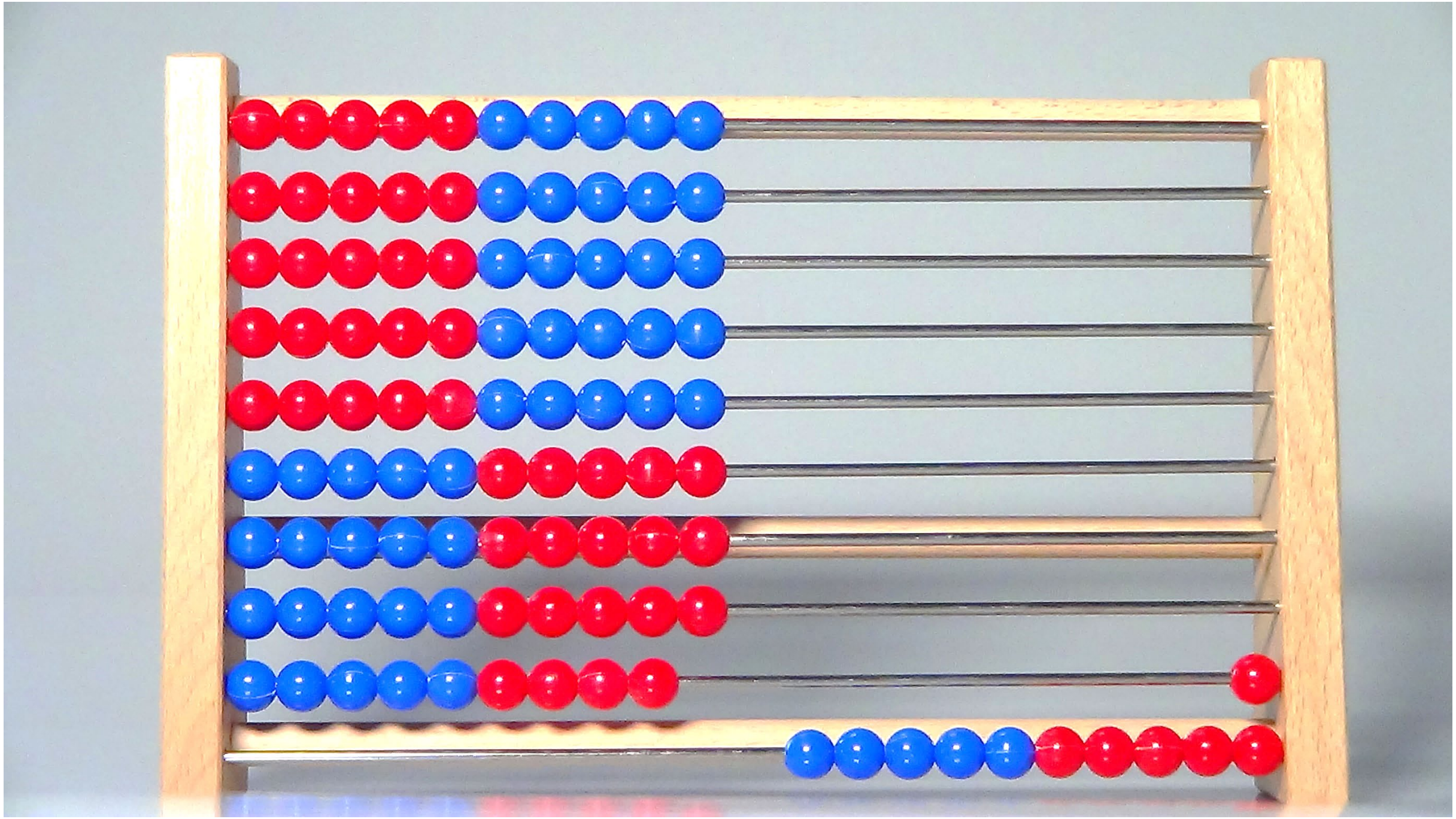

	8	9	

Geschafft!
Du kannst gerne
nochmal alles
anschauen und üben.

© 2020 Marion Selg