Übung

Zahlauffassung an Mehrsystemblöcken
(schnelles Sehen)

Zahlenraum bis 100

Welche Zahl ist hier gelegt?

Sprich die Zahl laut und schreibe sie auf ein kariertes Blatt Papier oder in dein Matheheft.

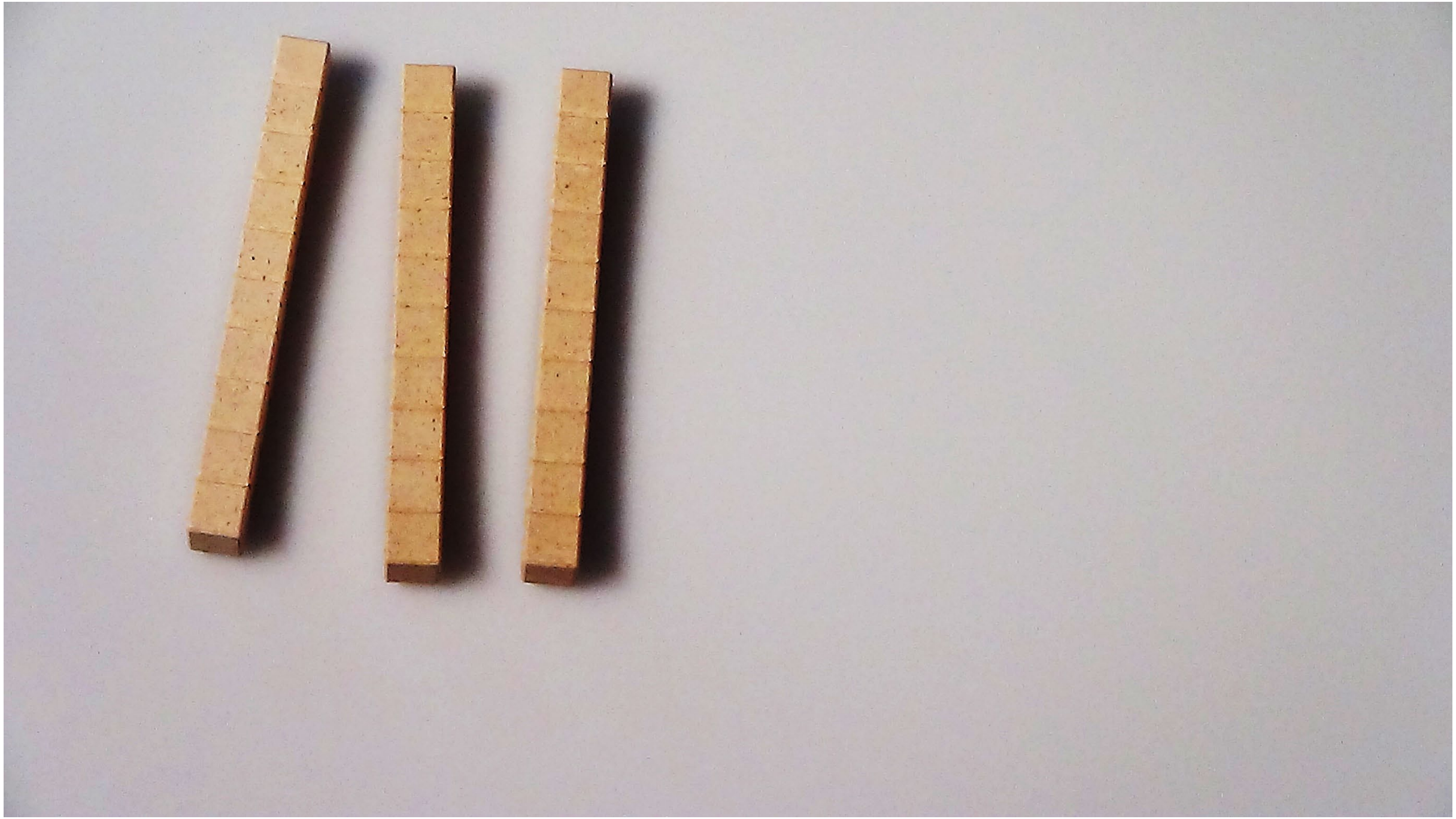

	30		

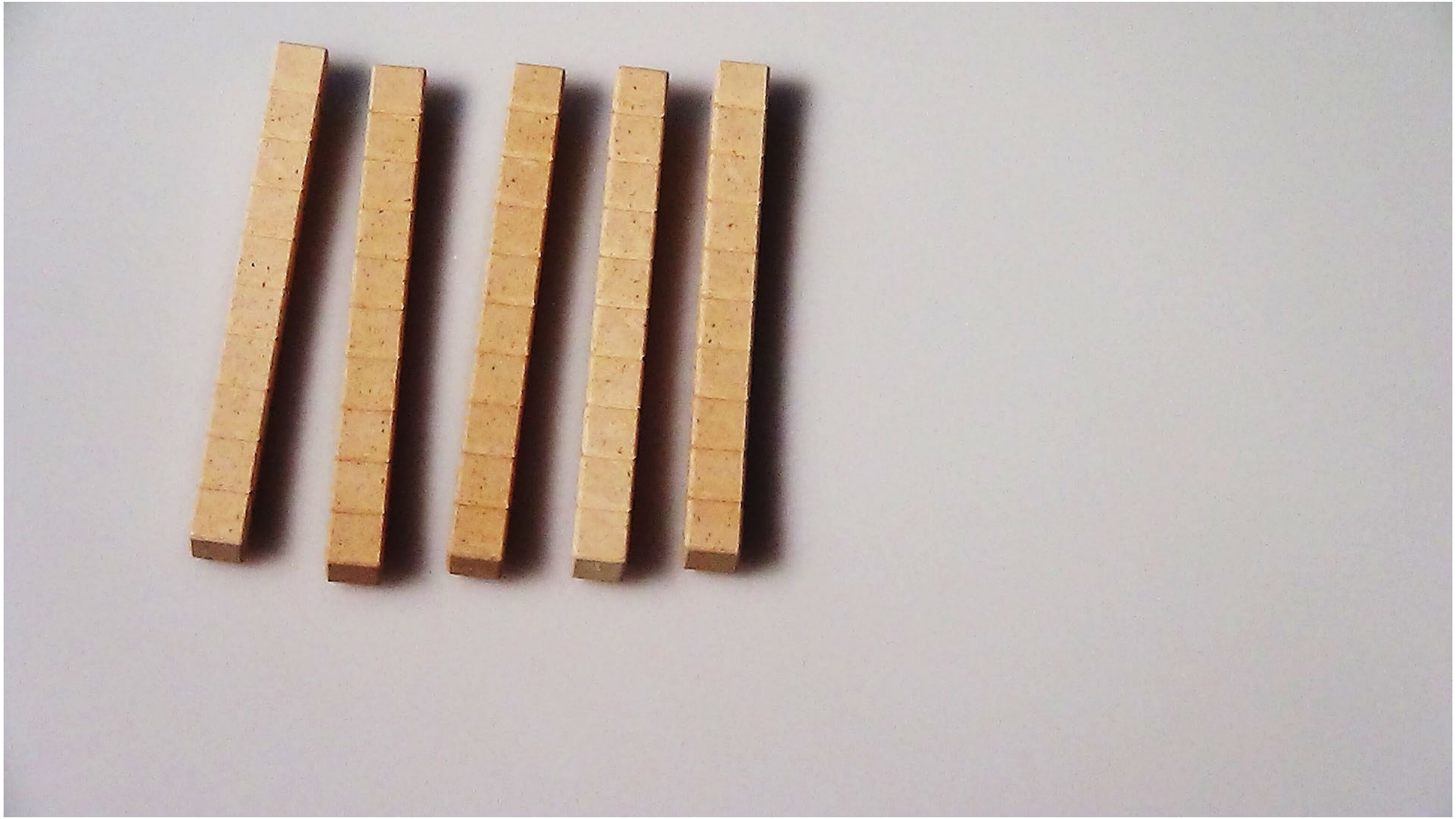

	50		

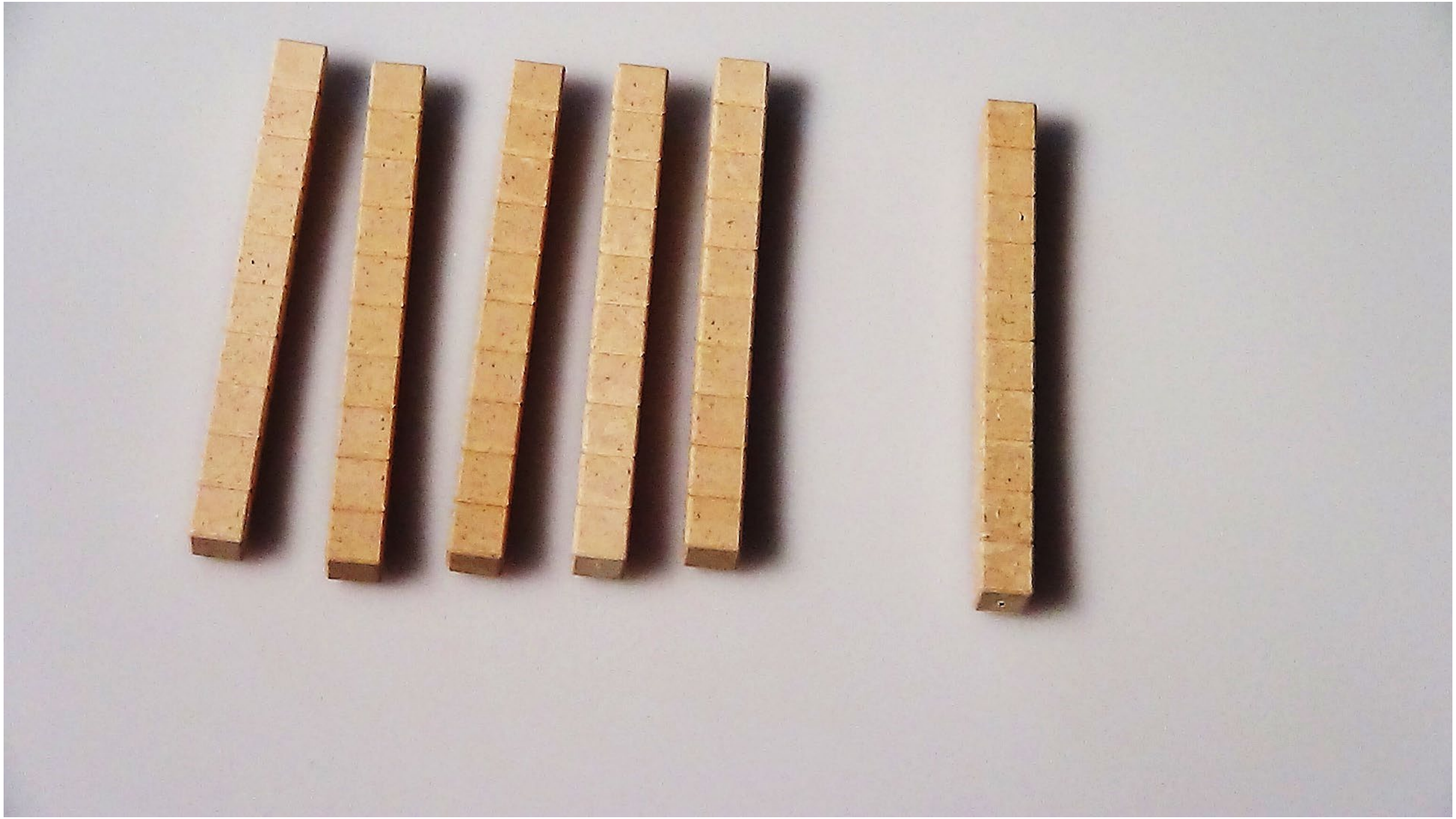

	60		

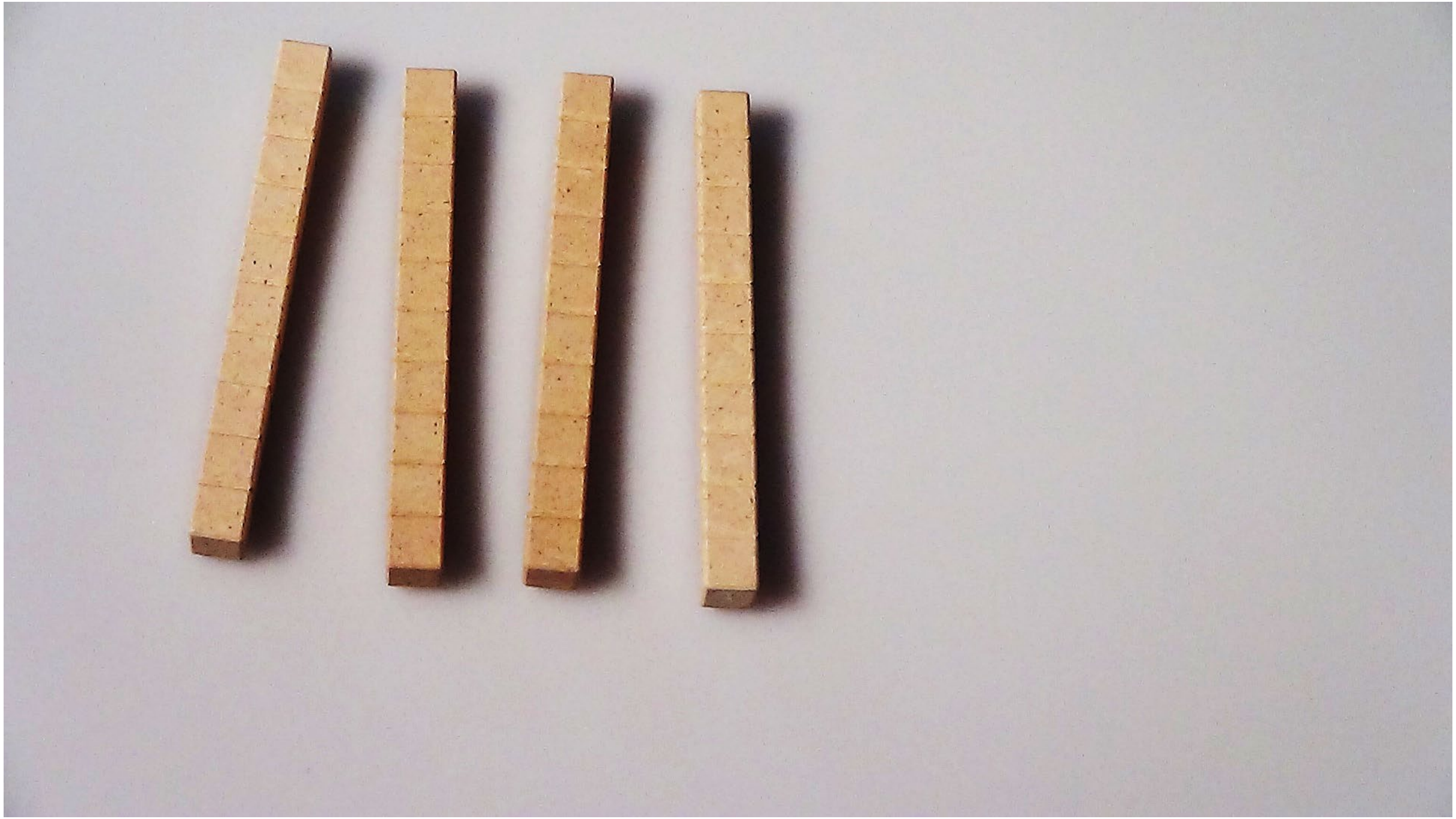

	40		

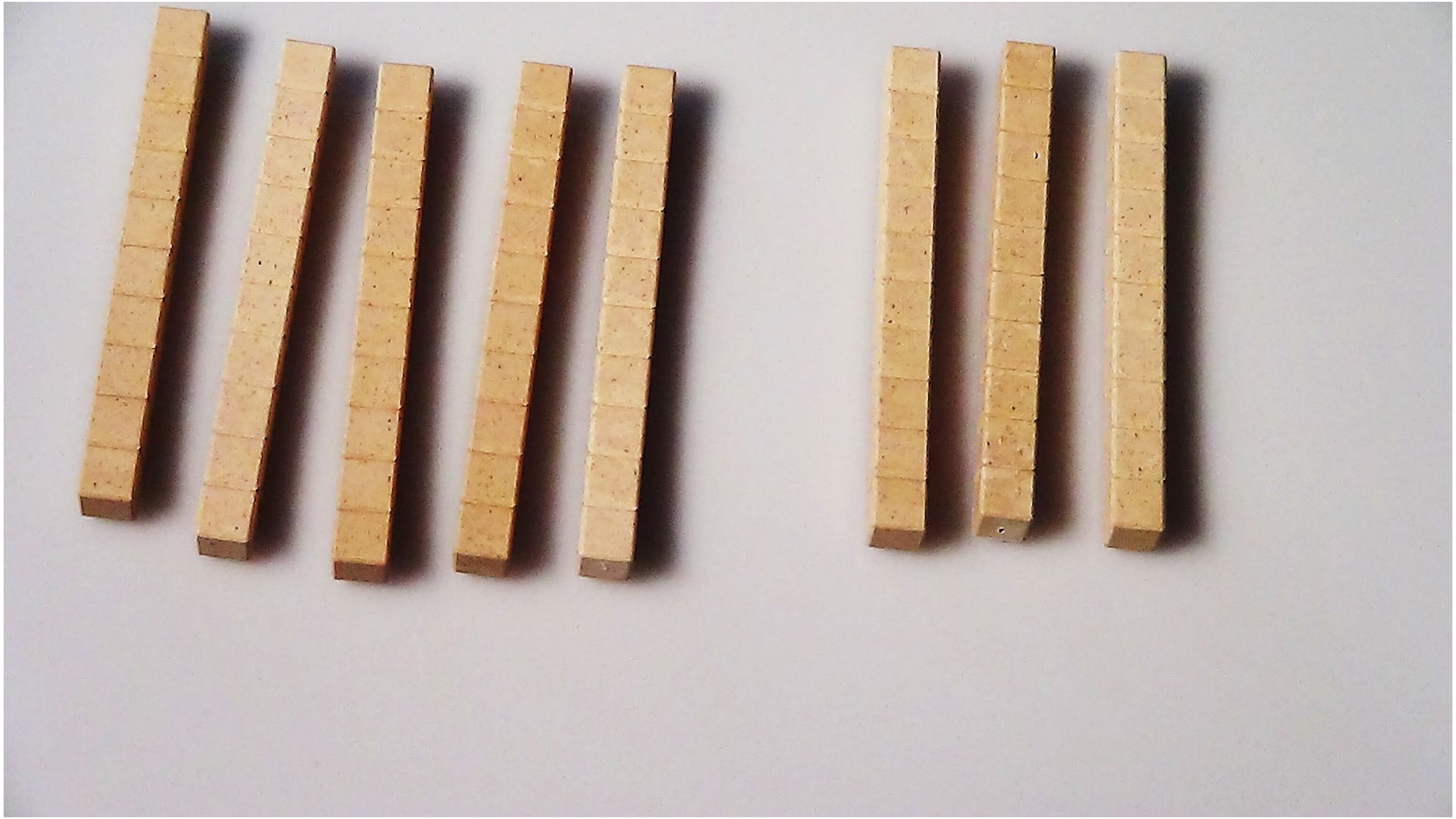

	80		

	70		

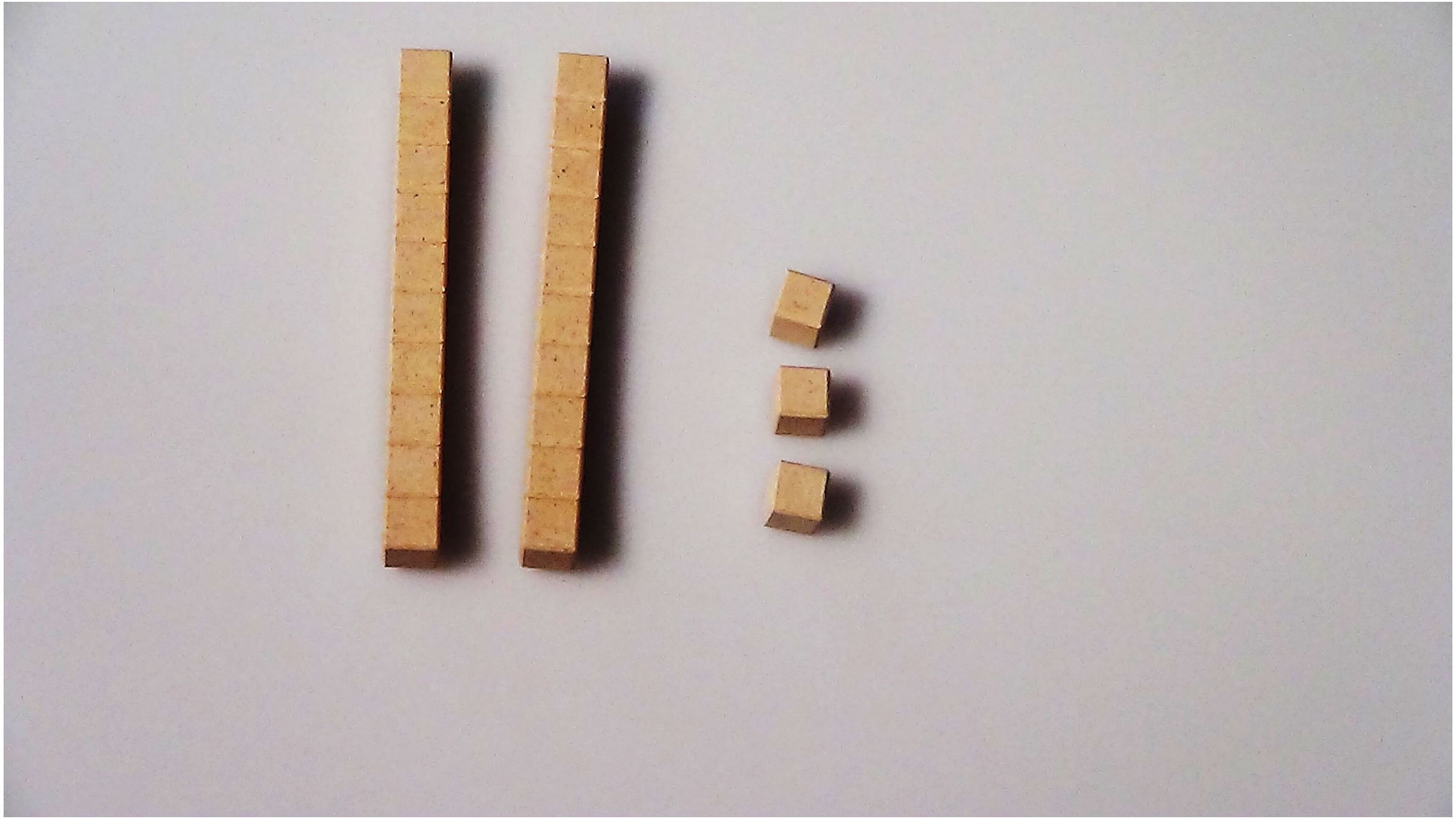

	2	3	

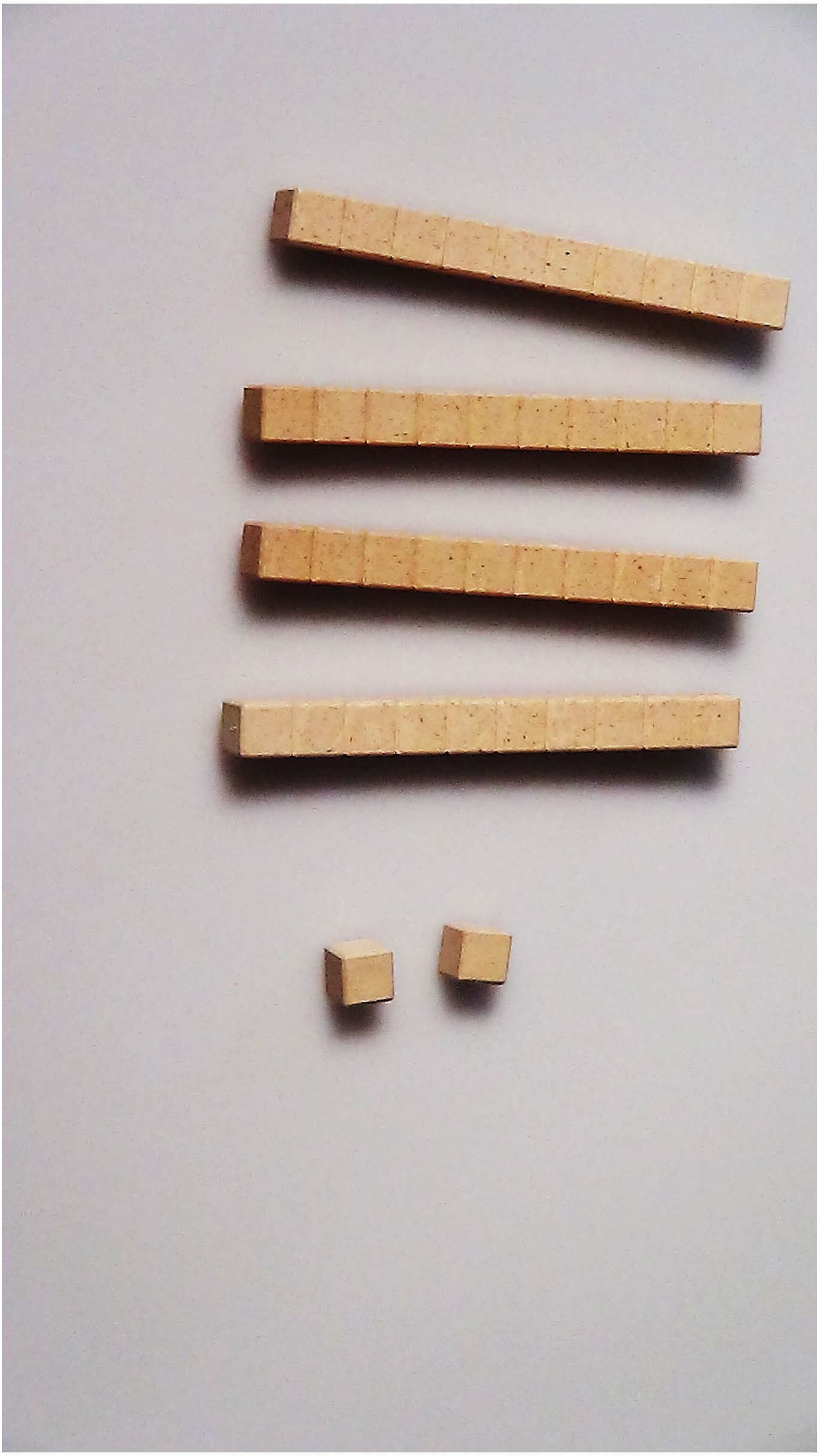

	4	2	

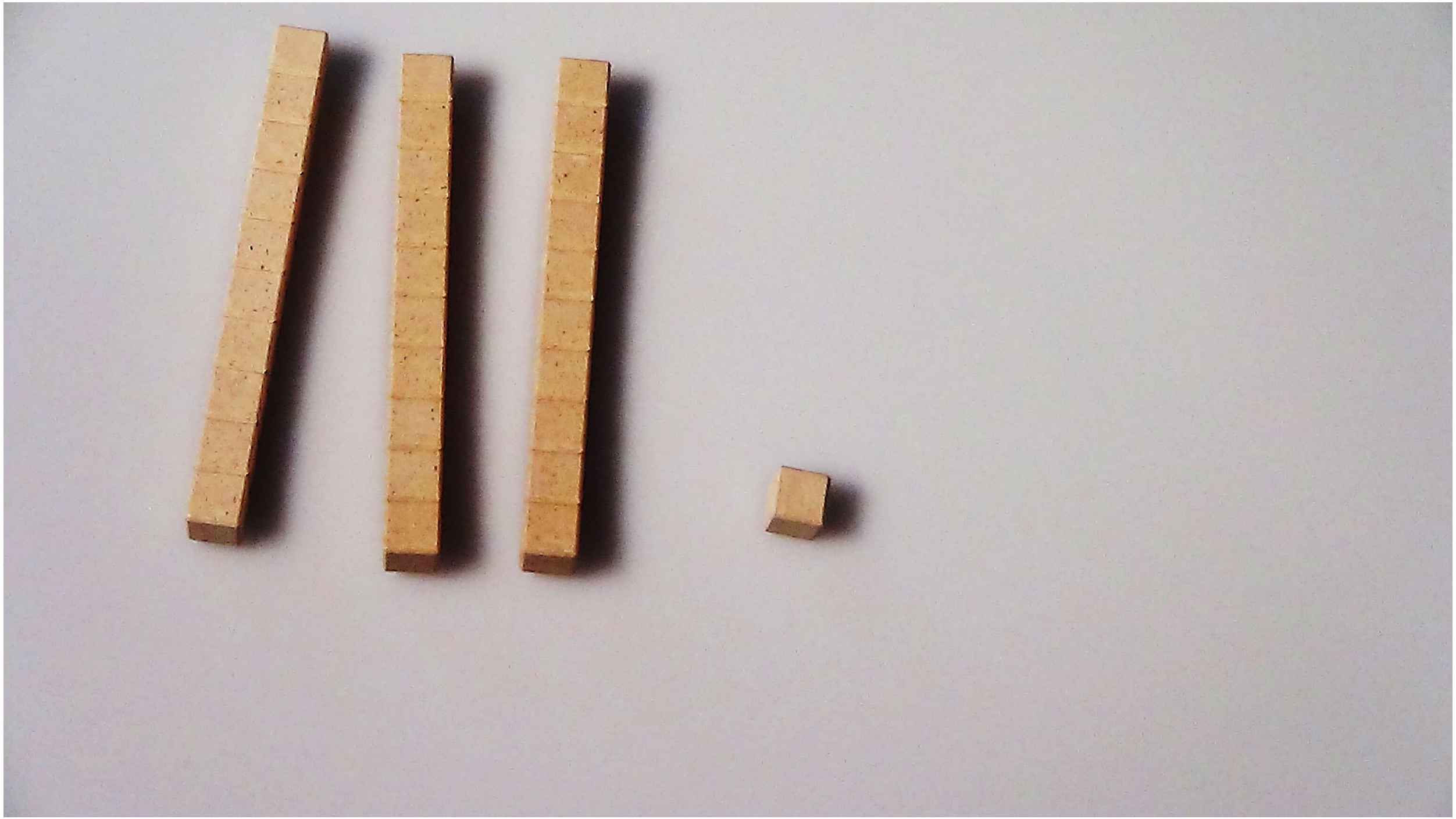

	3	1	

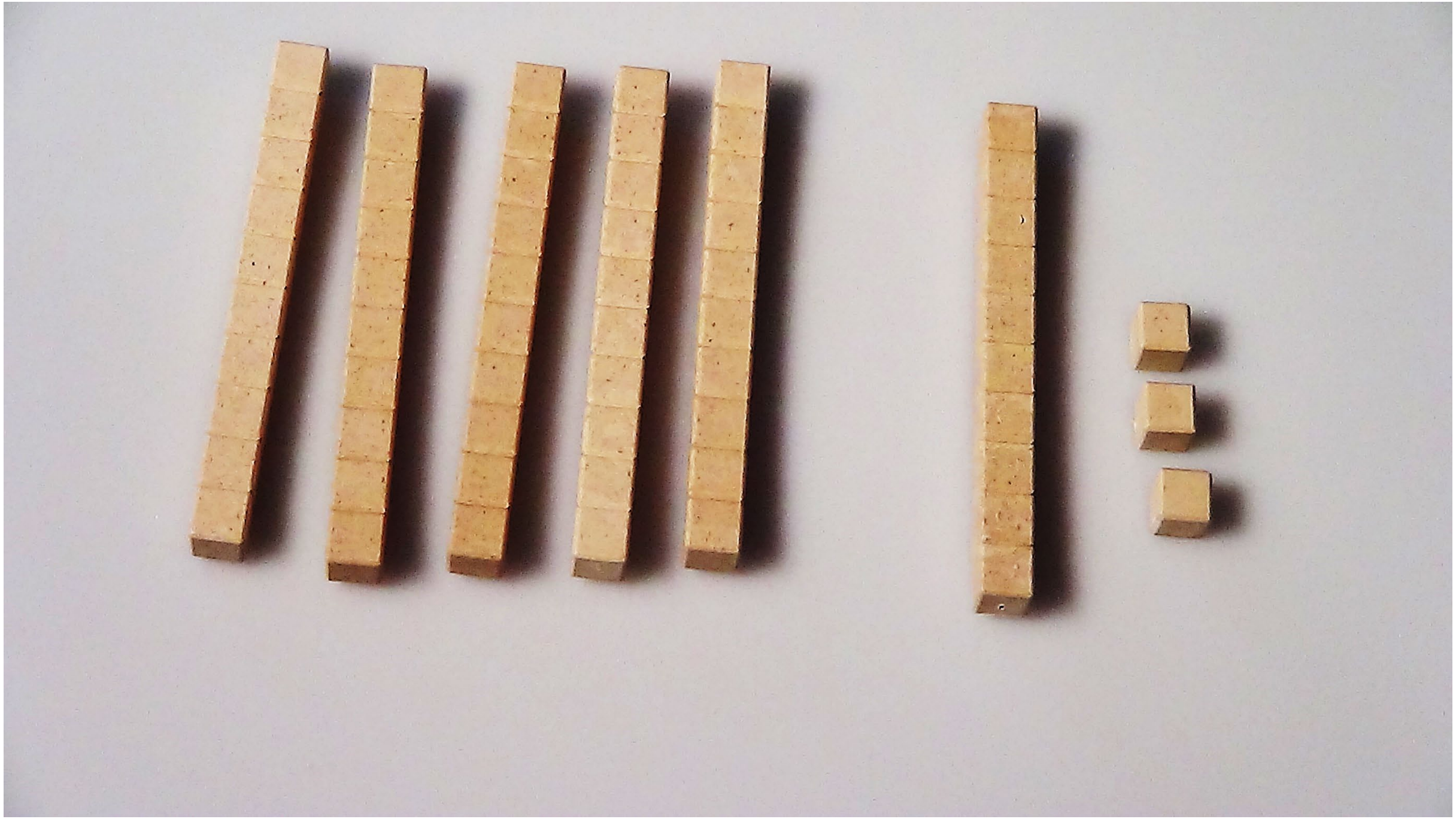

	6	3	

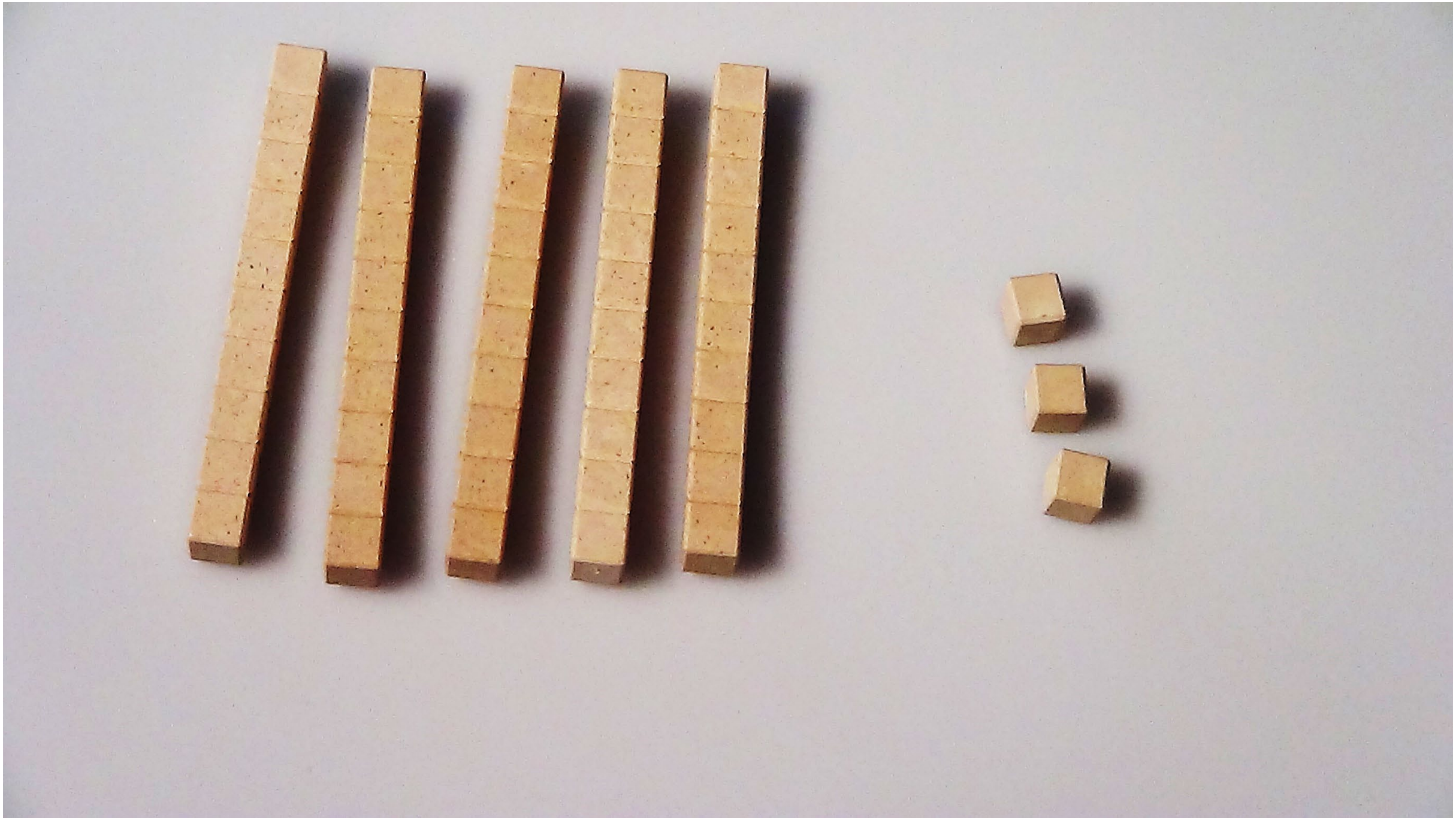

	5	3	

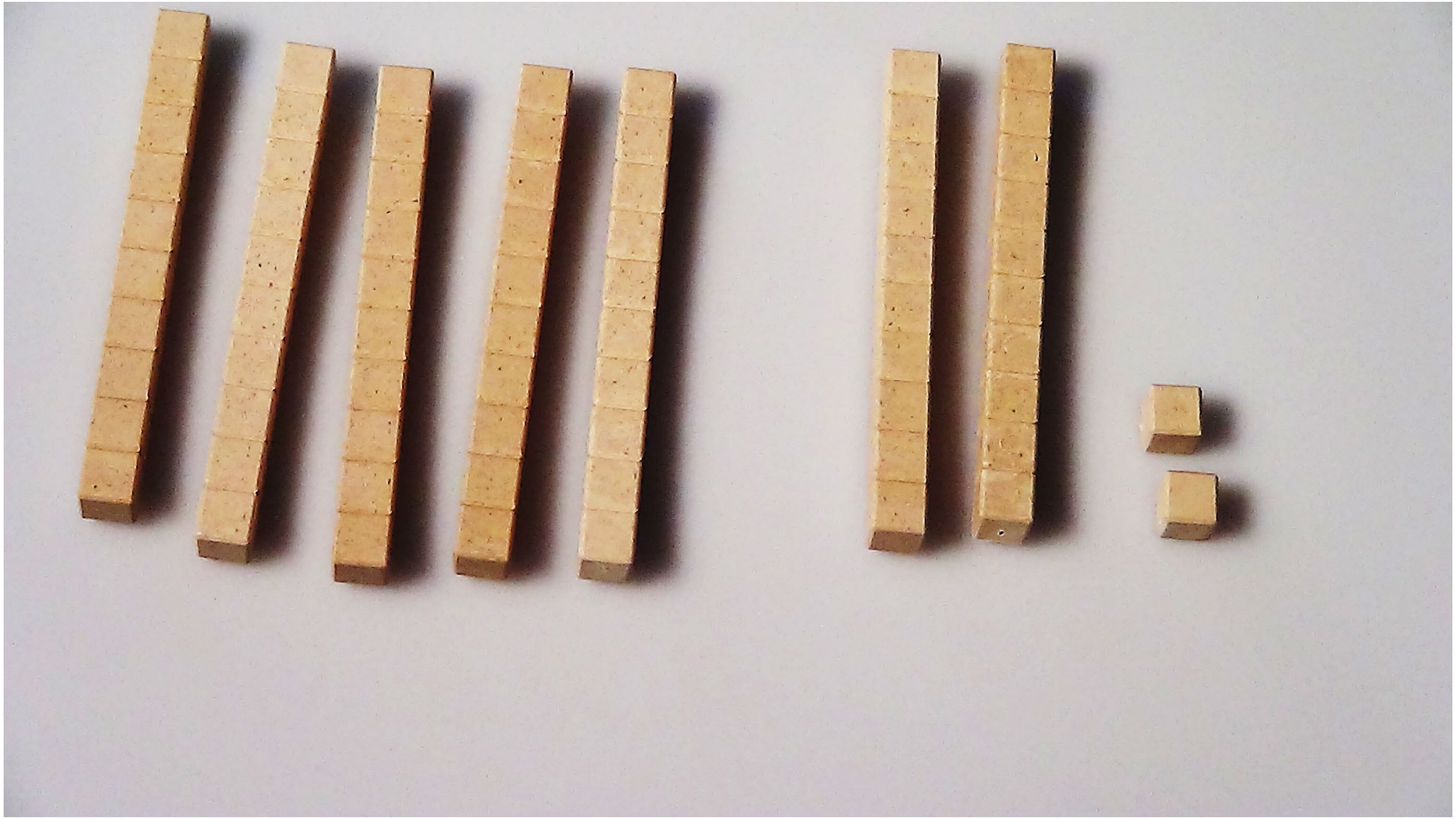

	7	2	

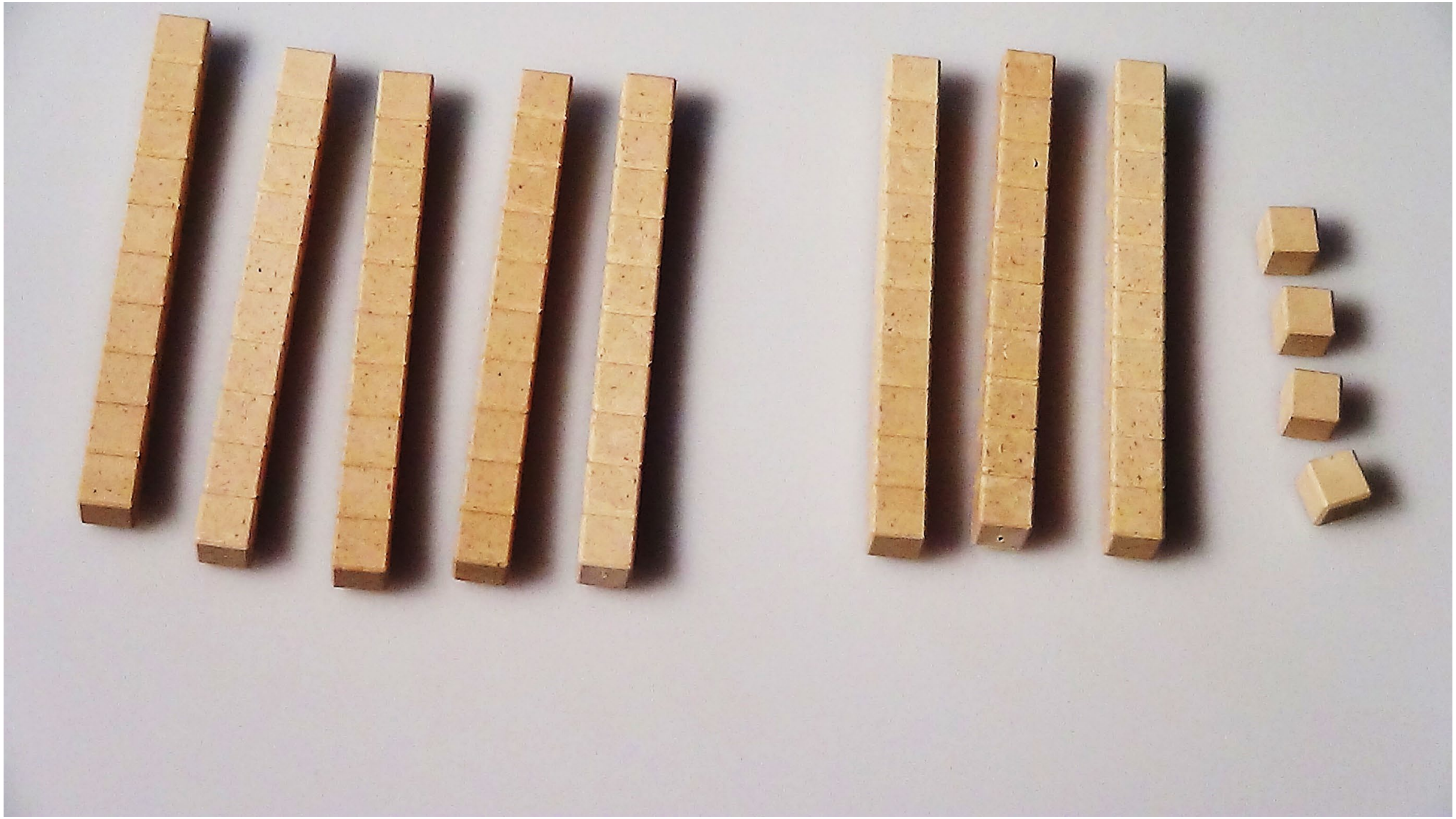

	8	4	

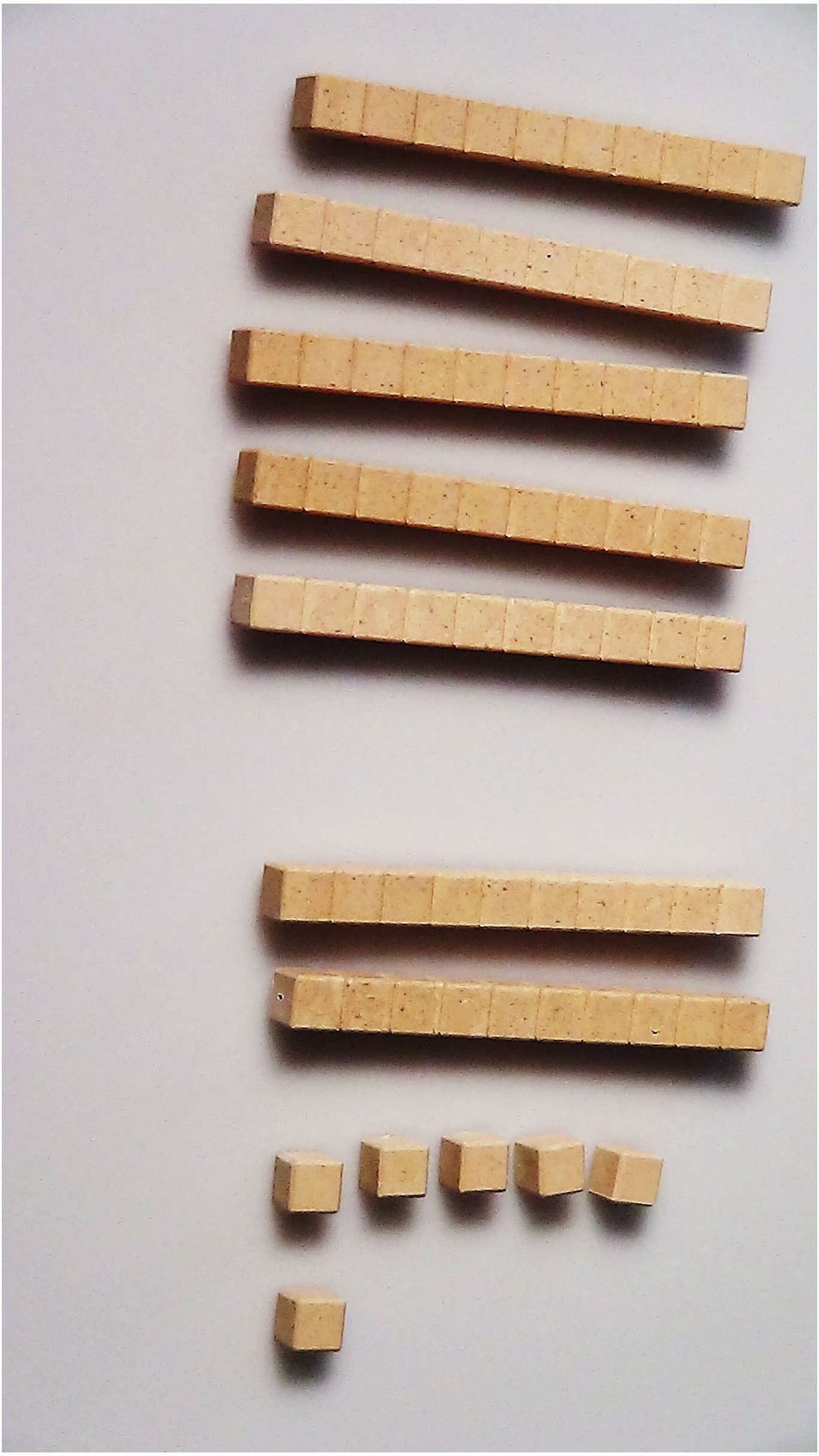

	7	6	

Geschafft!
Du kannst gerne
nochmal alles
anschauen und üben.

© 2020 Marion Selg