Übung

Zahlauffassung an Mehrsystemblöcken
(schnelles Sehen)

Zahlenraum über 100

Welche Zahl ist hier gelegt?

Sprich die Zahl laut und schreibe sie auf ein kariertes Blatt Papier oder in dein Matheheft.

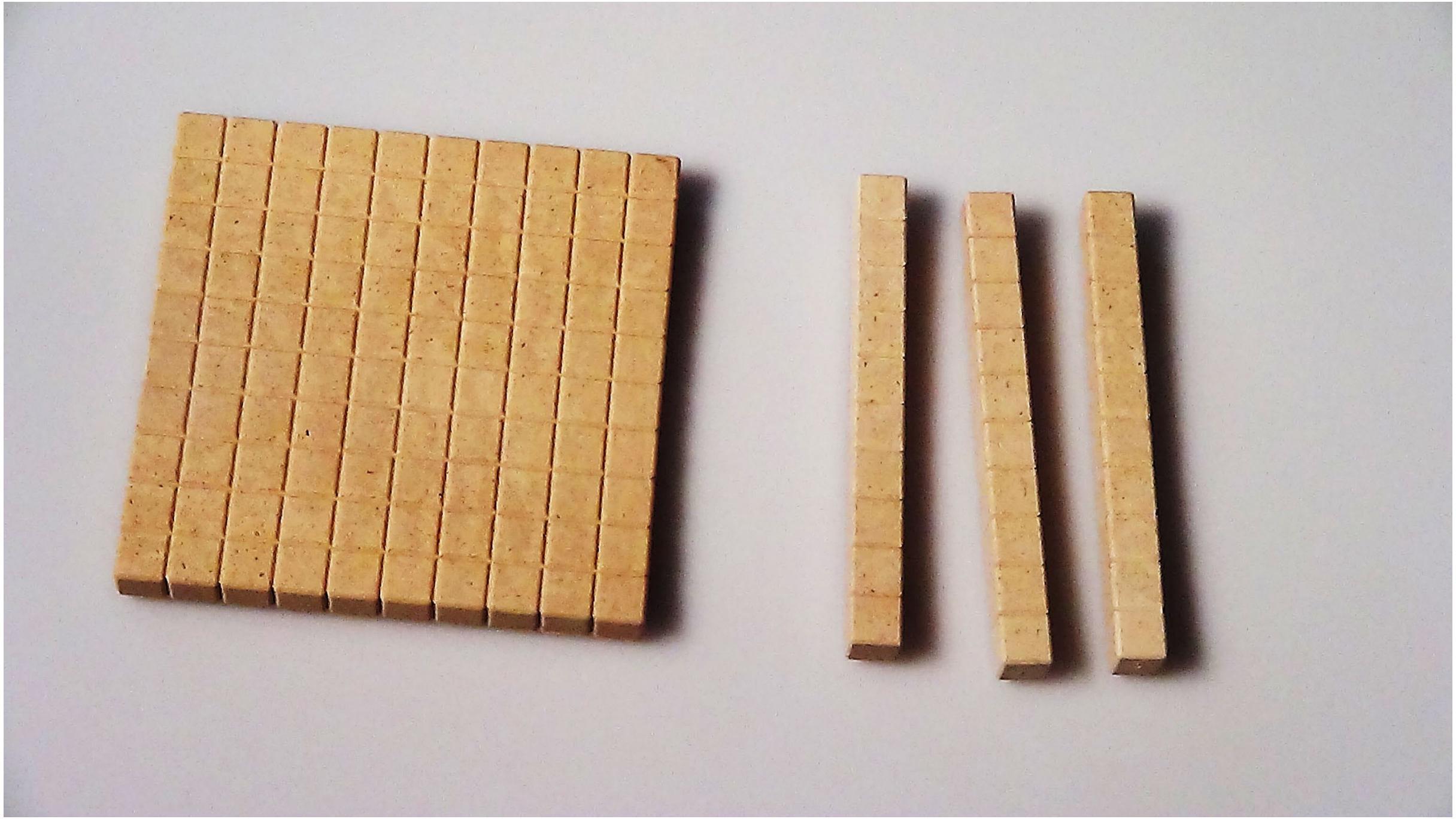

	1	3	0	

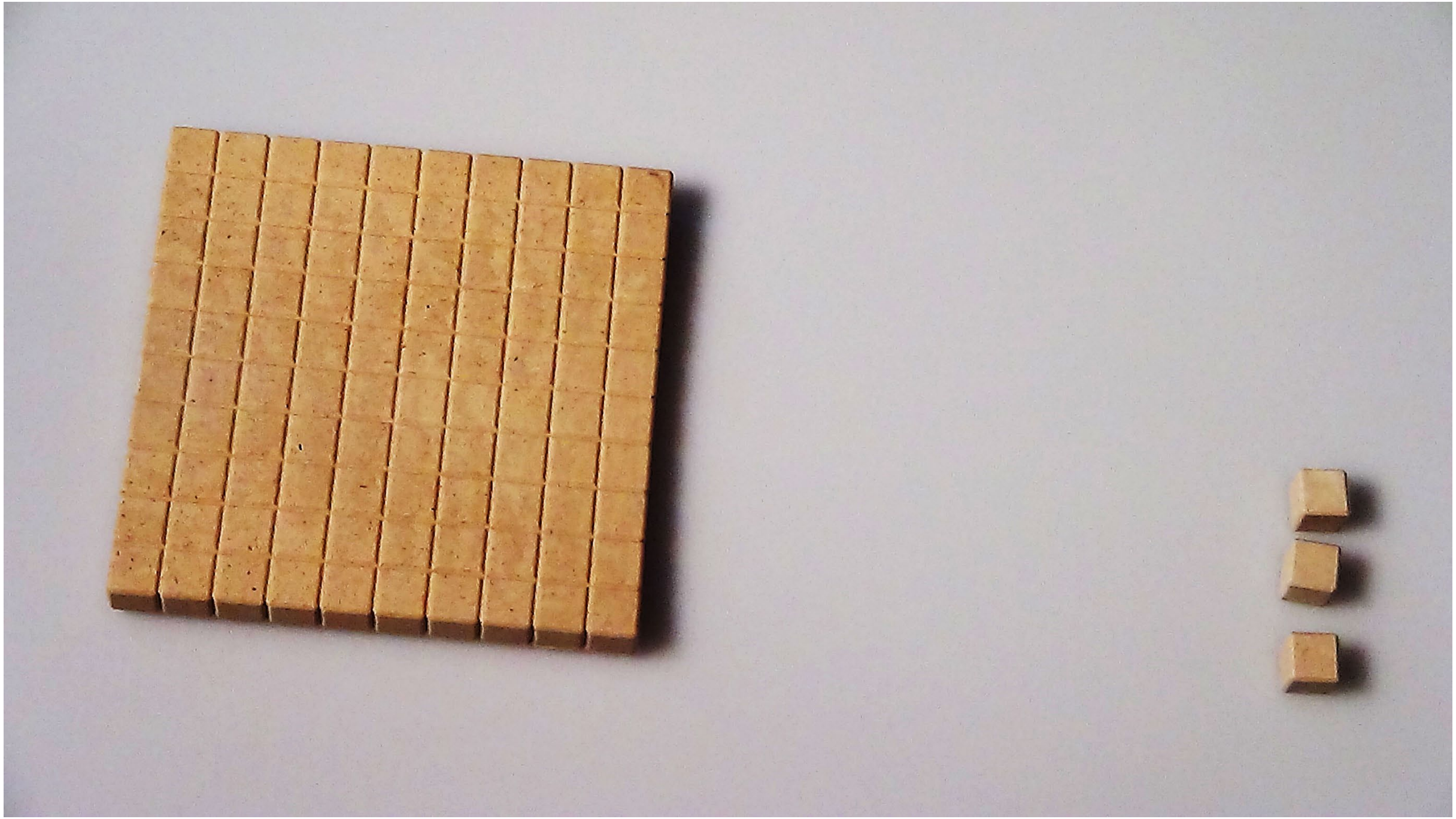

	1	0	3	

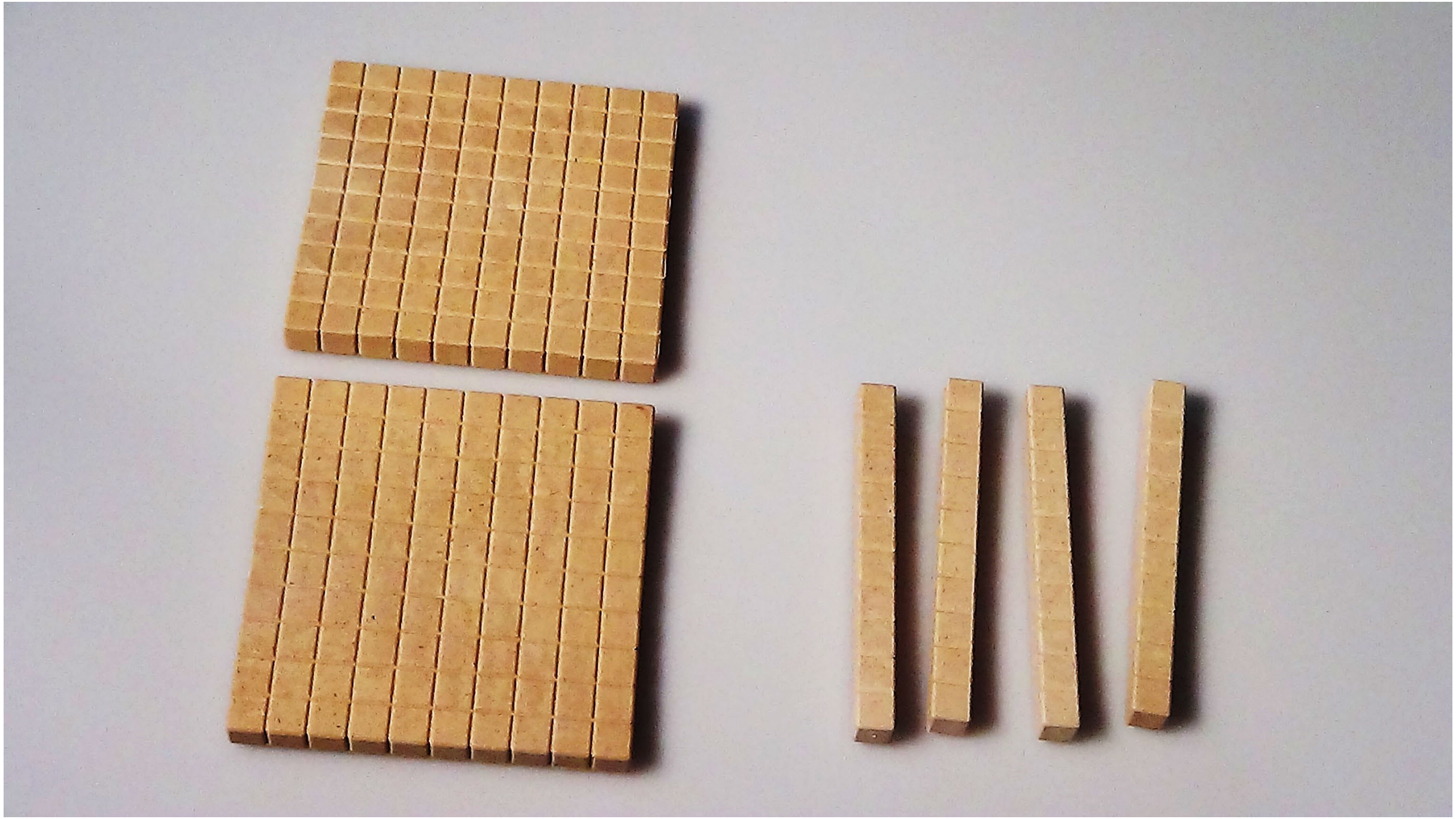

240

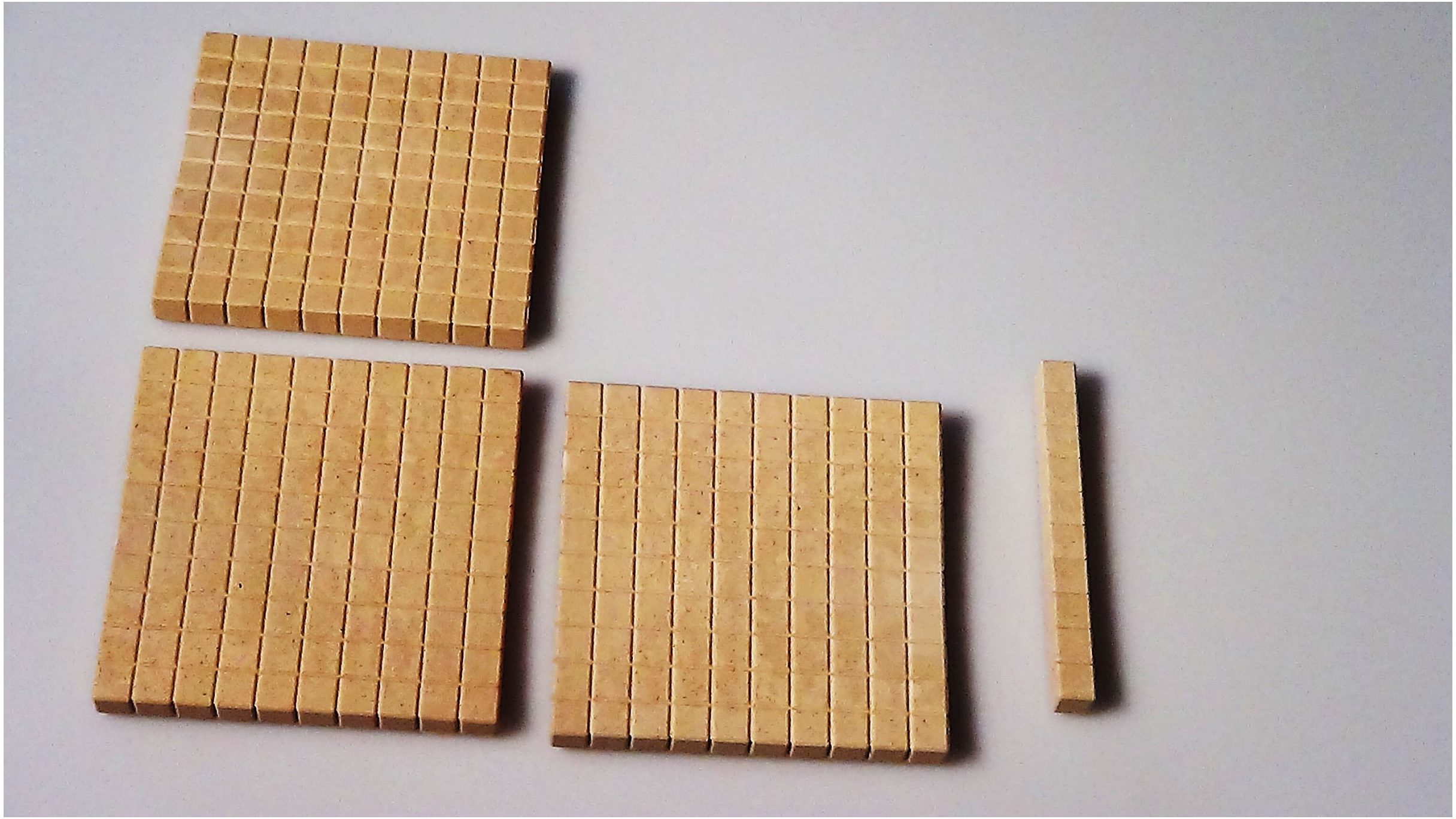

	3	1	0	

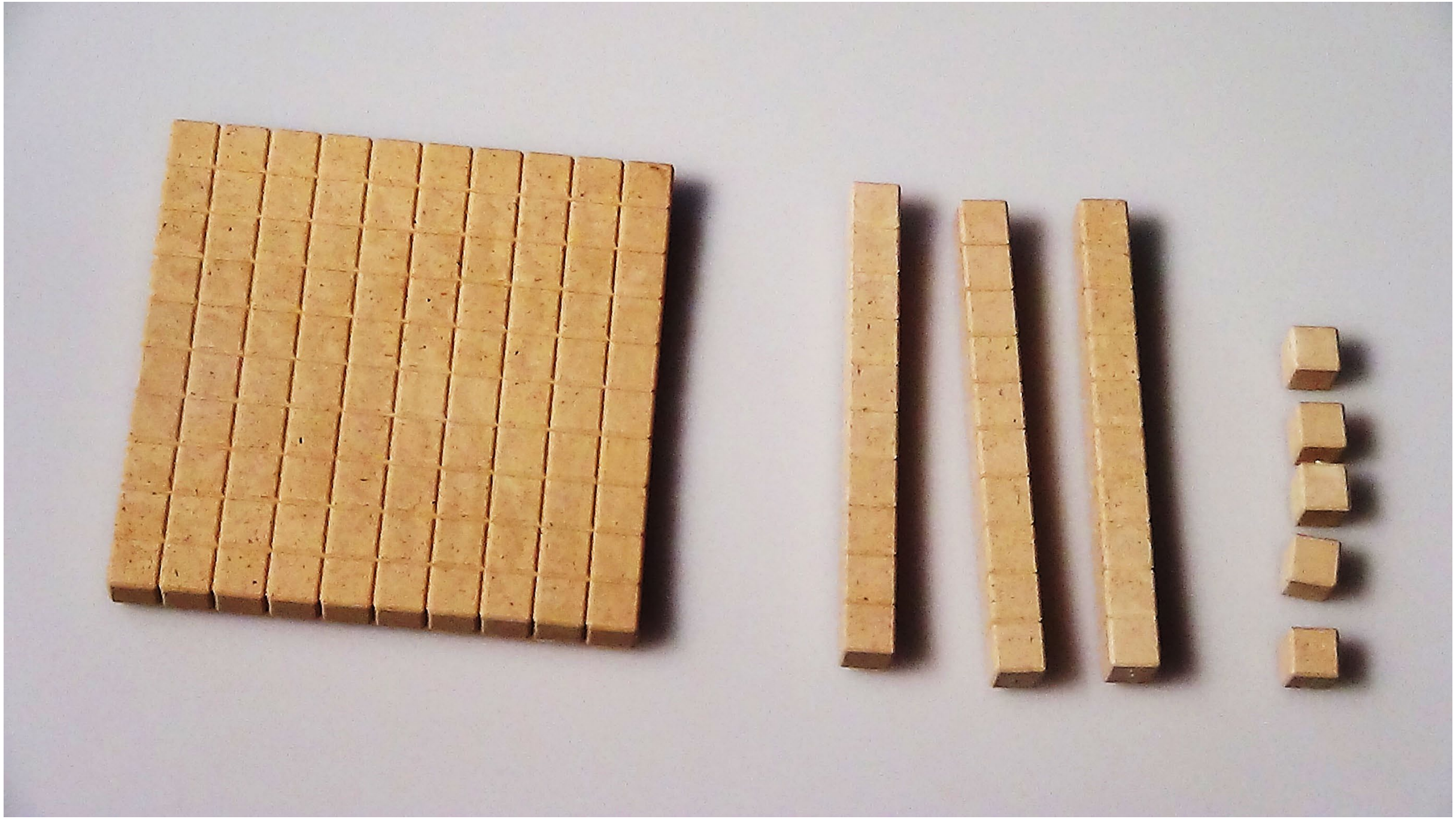

	1	3	5	

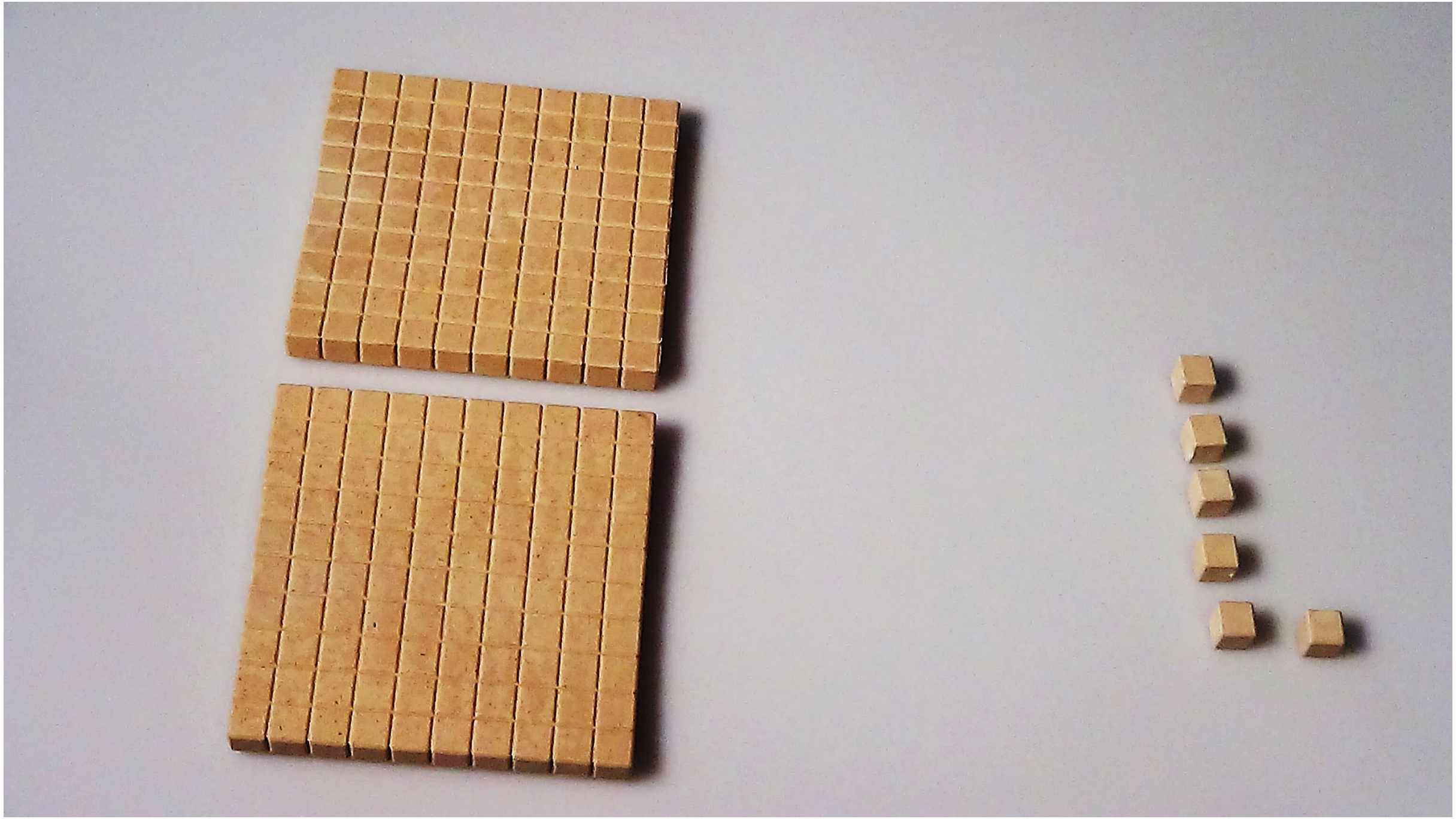

206

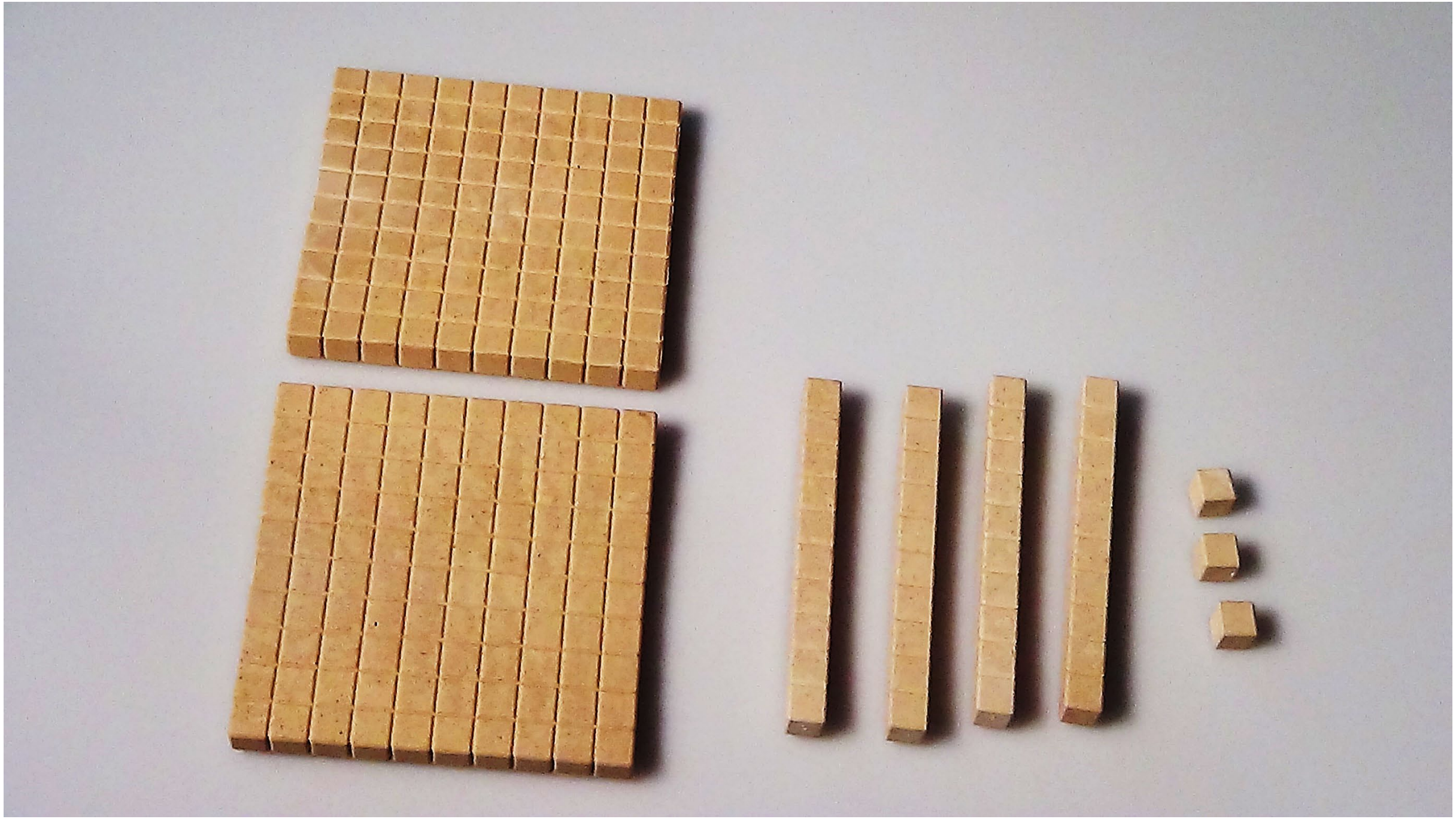

	2	4	3	

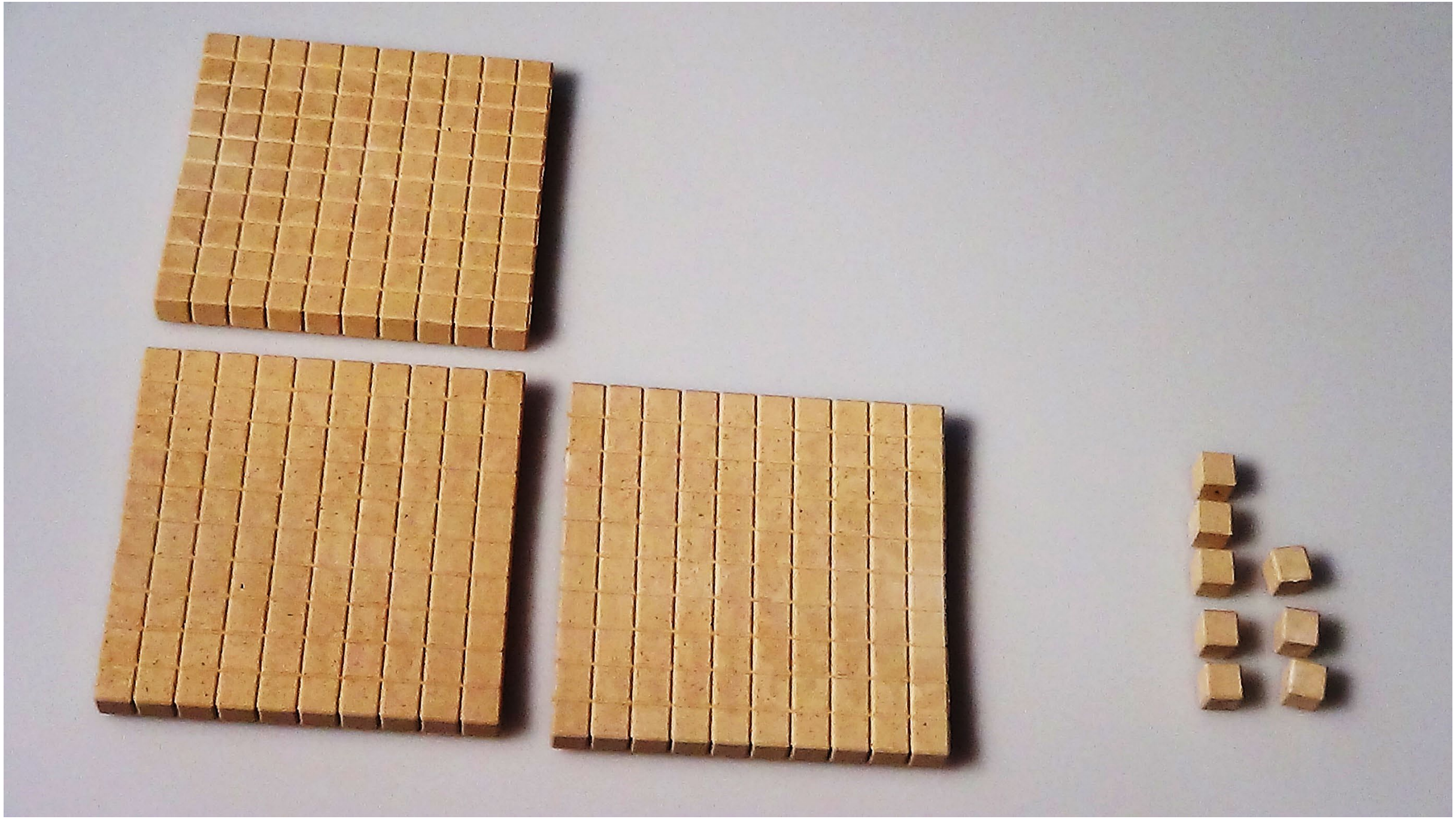

	308			

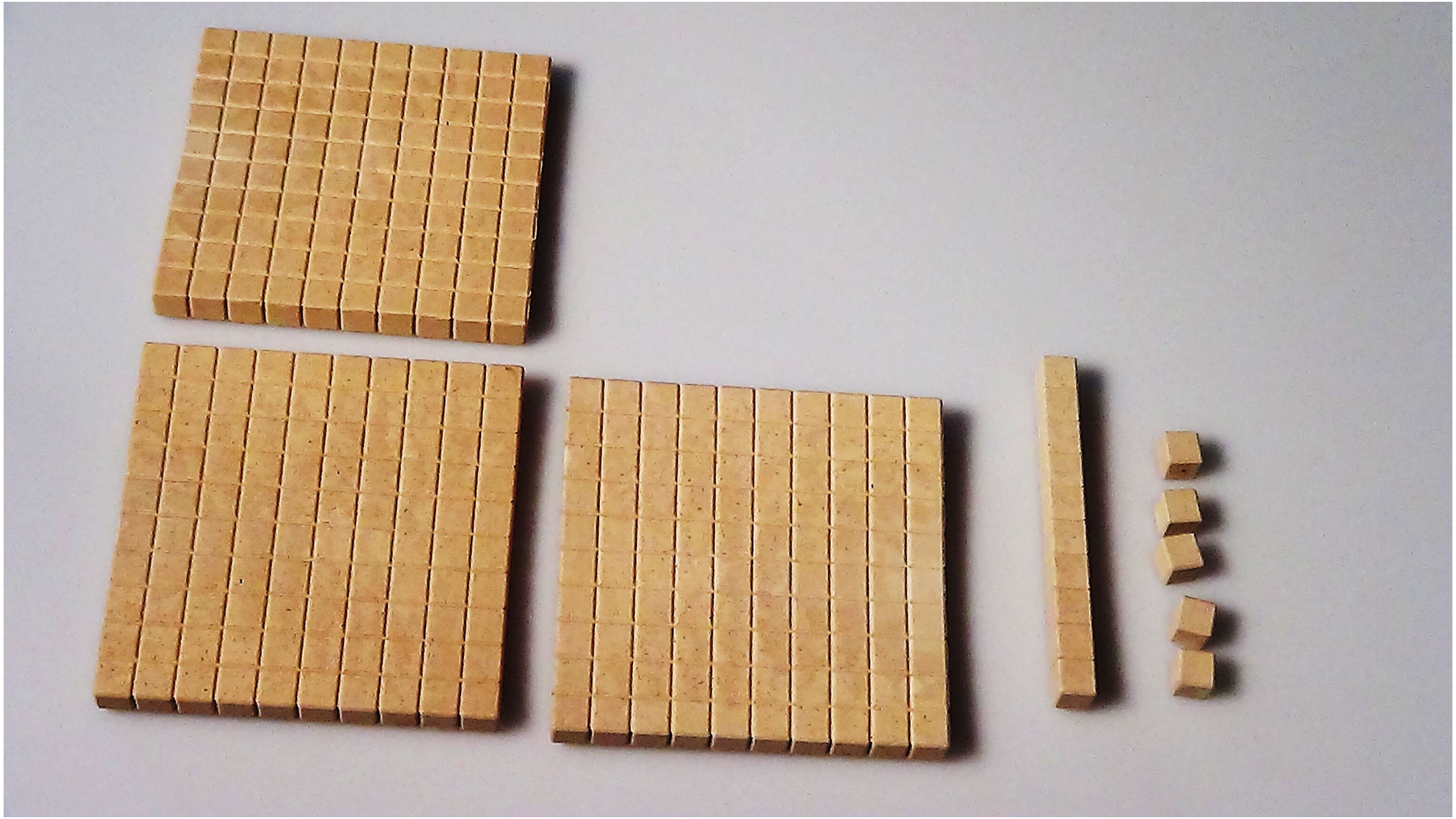

	3	1	5	

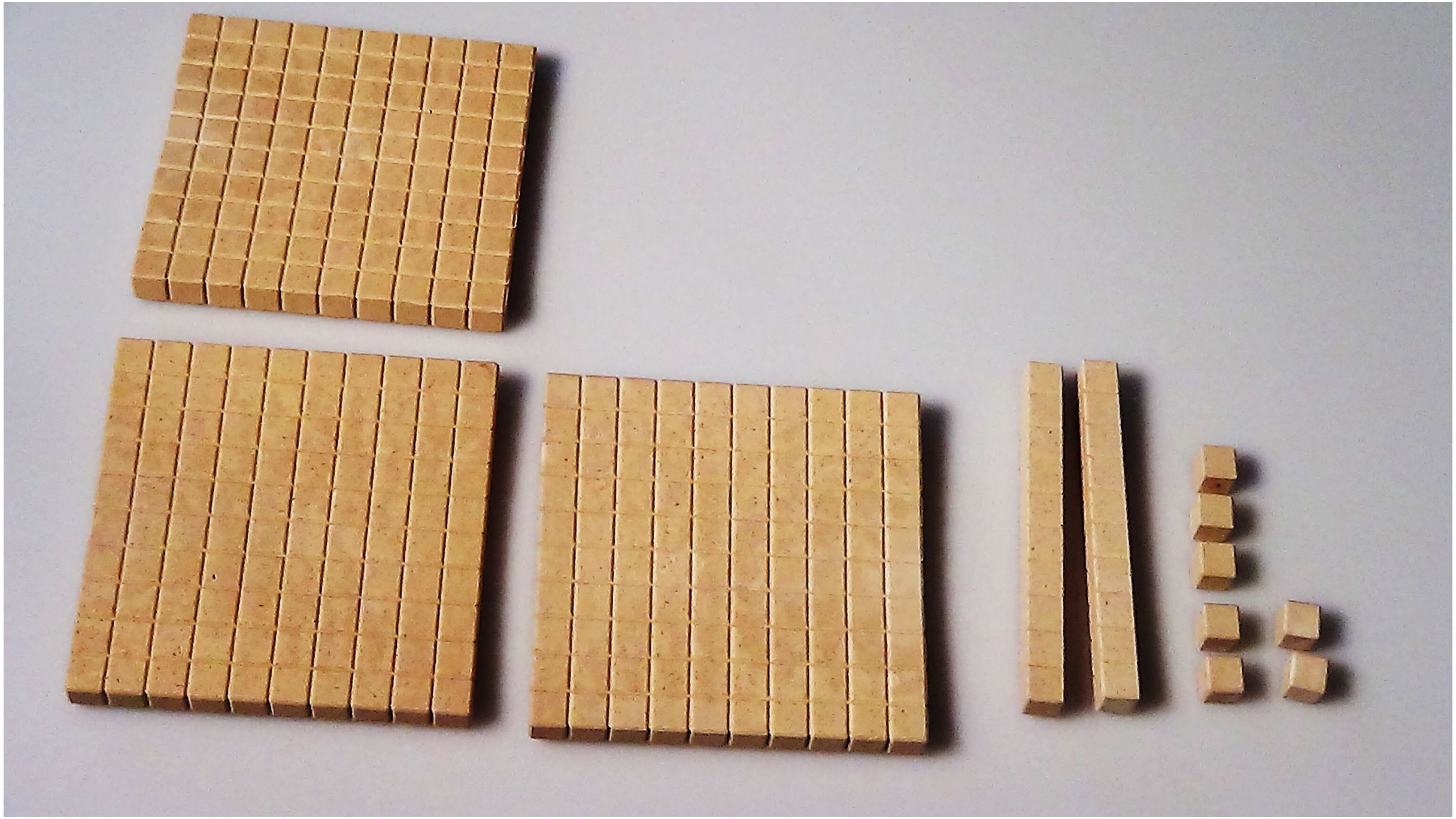

	3	2	7	

Geschafft!
Du kannst gerne
nochmal alles
anschauen und üben.

© 2020 Marion Selg